Treasure + Skulls

Teacher's Guide

Grades 6 - 9

Woot Math
support@wootmath.com
1-855-WOOT-MATH
1-855-966-8628
@wootmath

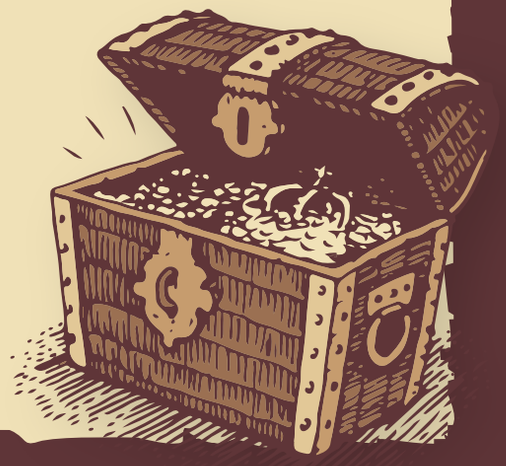

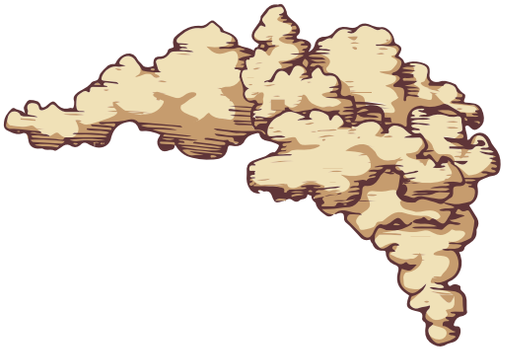

Location

An unidentified sinkhole (about 200 feet down) on the Island of Bones, leading to a series of underground caves and rivers (similar to the cenotes of the Yucatan peninsula). Unknown to you, also the entrance to the rival pirate gang's lair.

Characters

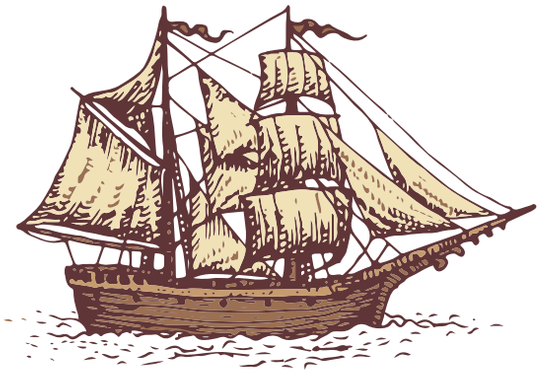

Elena Curnow - "The Magpie of the High Seas", the pirate captain who left you and several of your shipmates in the sinkhole for insubordination
Sadie "Swallowtail" Twynam - the rival pirate captain, with whom Curnow has an uneasy truce (but who secretly plans to betray your captain to the x government)

Day 1

Explore the sinkhole -
Reveal that it is an entrance
to Swallowtail's lair -
Break in

☠ **Solve for the pattern that will allow you to turn stones on the cavern wall without getting skewered by poison-tipped darts.**

Slide 9

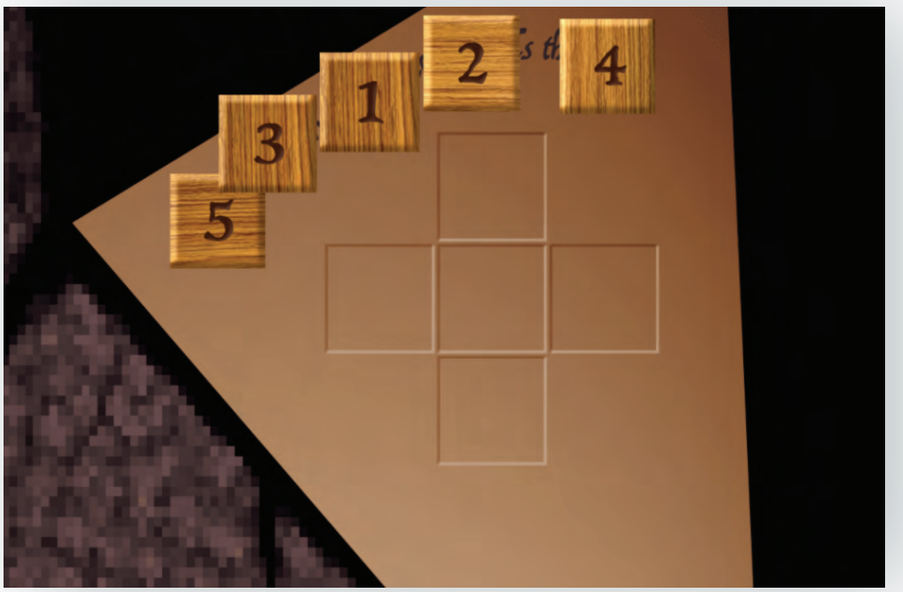

In these puzzles, arrange the pieces so the sum of the vertical tiles is equal to the sum of the horizontal tiles.

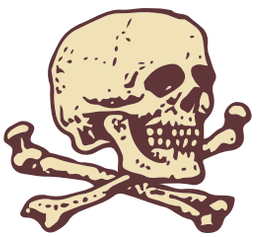

Solution:
Vertical: 3 5 2
Horizontal: 4 5 1

Slide 10

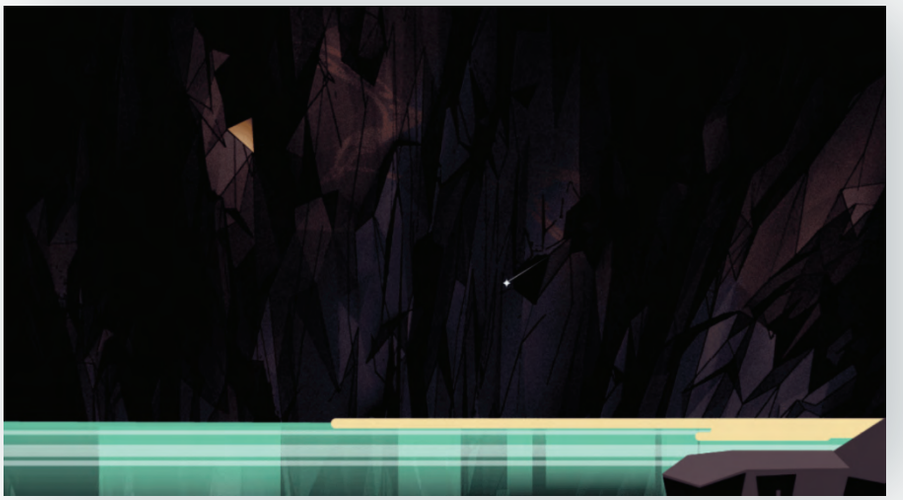

Students should find the small tan triangle and move it to “reveal” the puzzle.

Slide 11

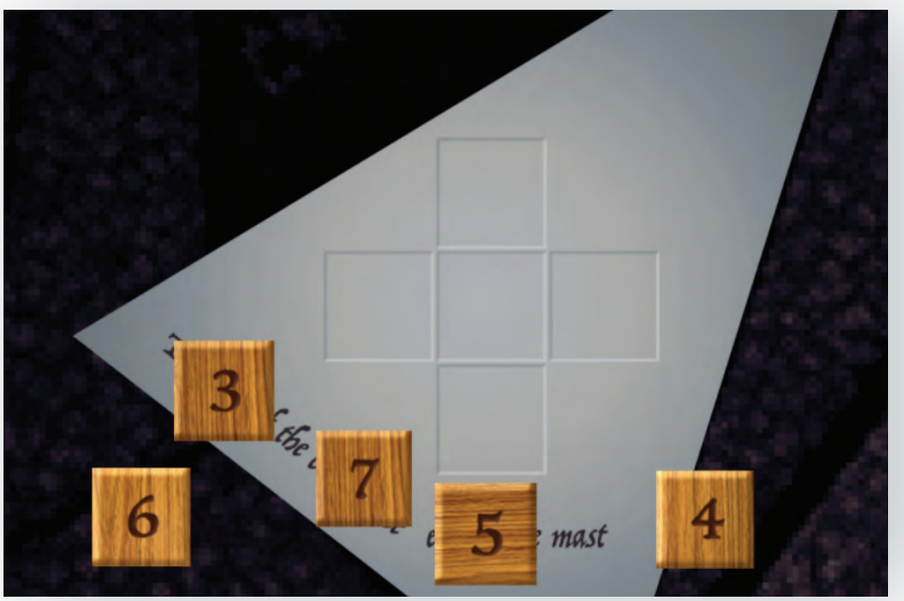

Solution:
Vertical: 6 3 5
Horizontal: 7 3 4

Slide 12

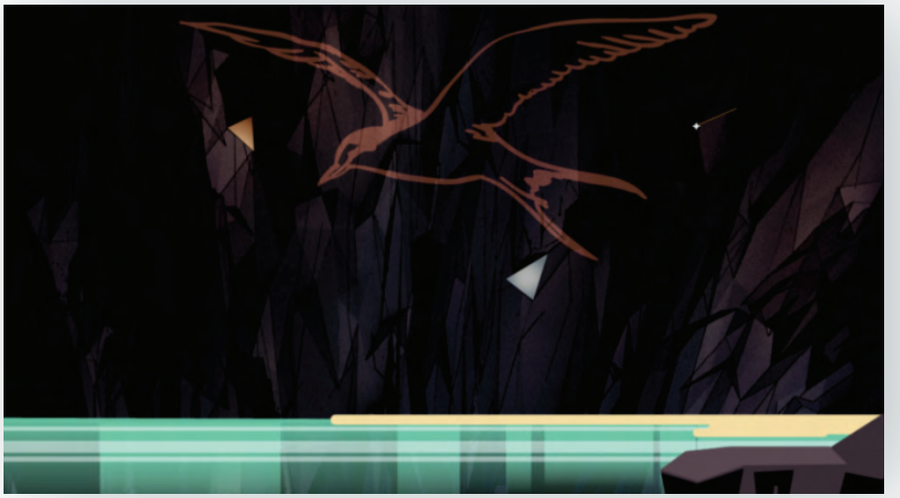

Students should move the little white triangle to reveal the puzzle.

Slide 13

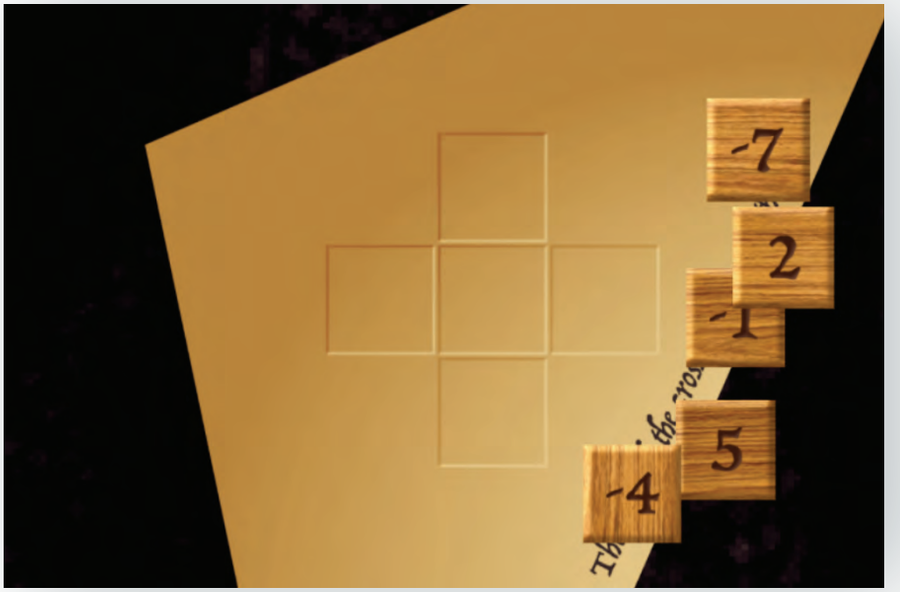

Solution:
Vertical: 2 -1 -4
Horizontal: 5 -1 -7

Slide 15

Arrange the pieces around the perimeter of the outlined swallowtail.

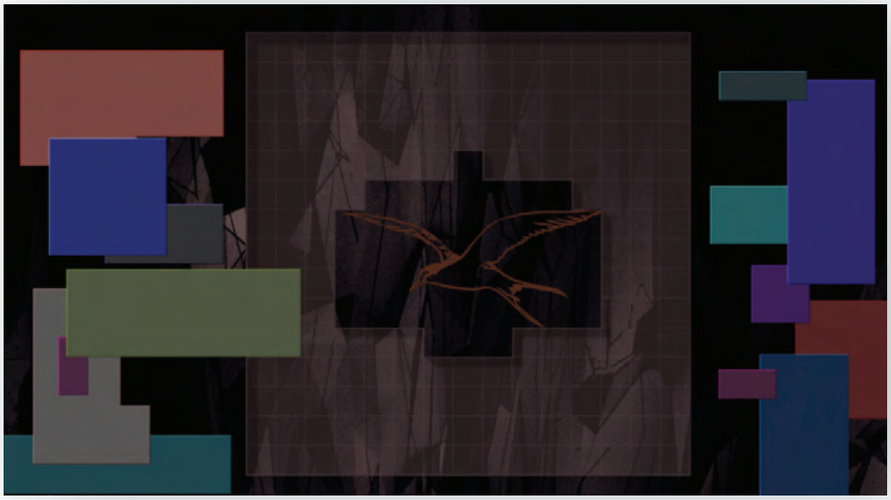

Solution:

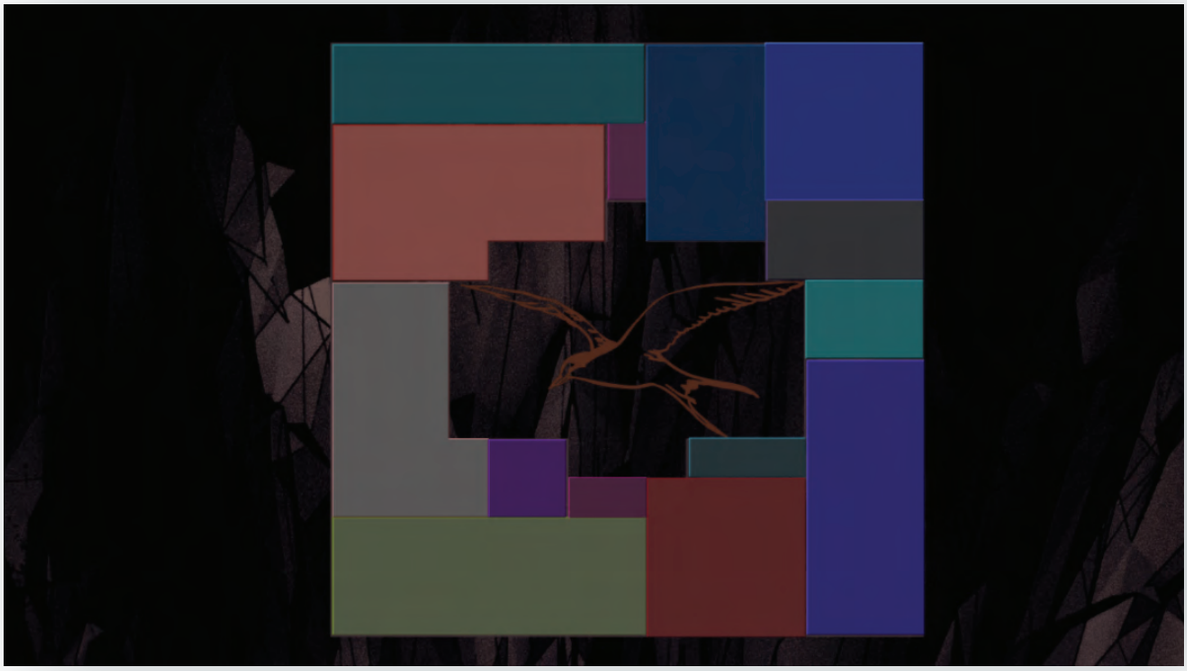

☠ **Solve the code in order to read the map.**

Slide 18

Complete the magic squares so that every row, column and diagonal have the same sum.

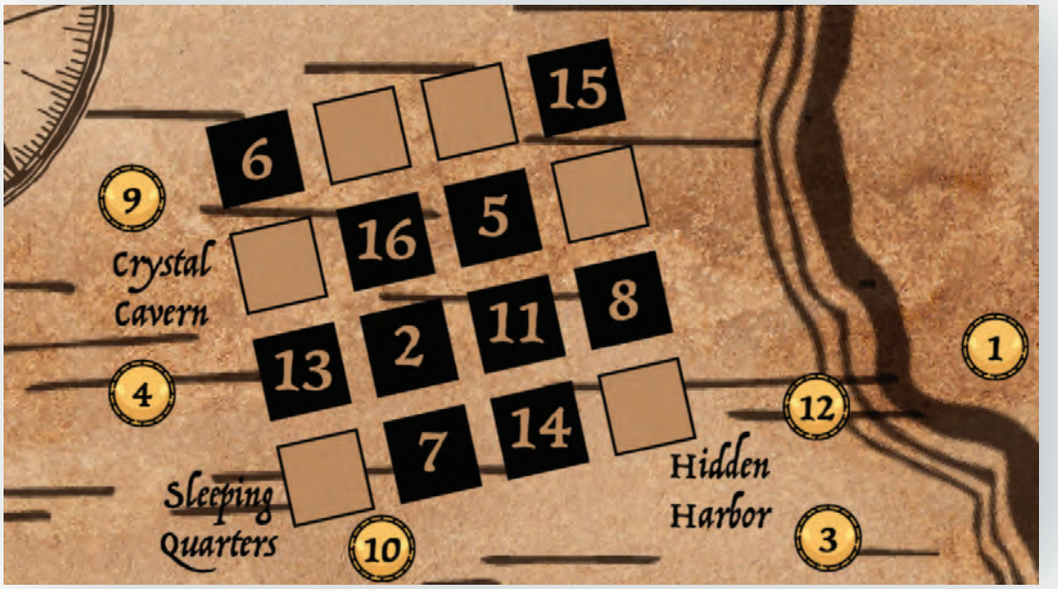

Solution:

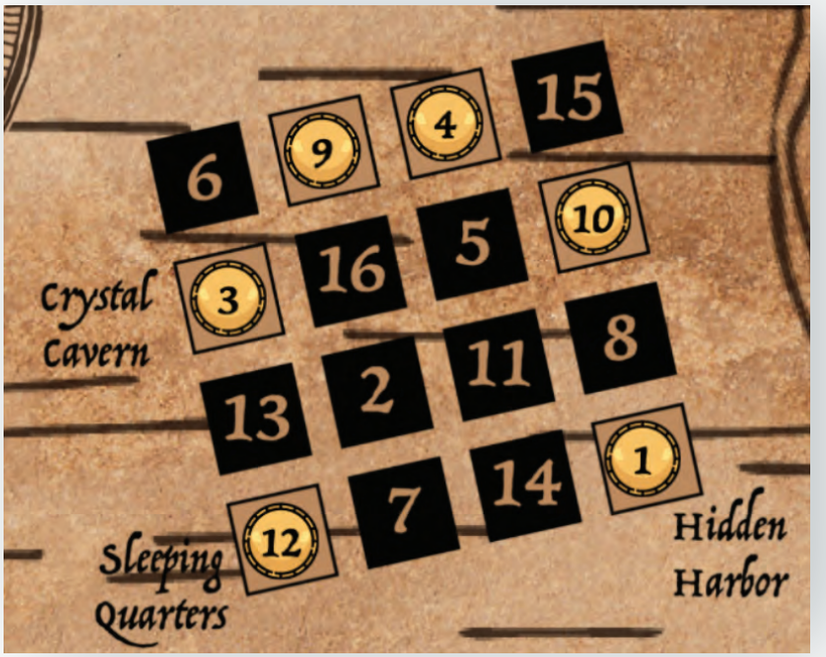

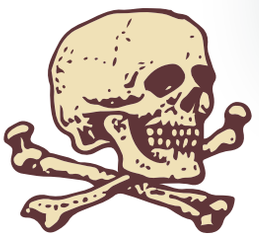

Slide 19

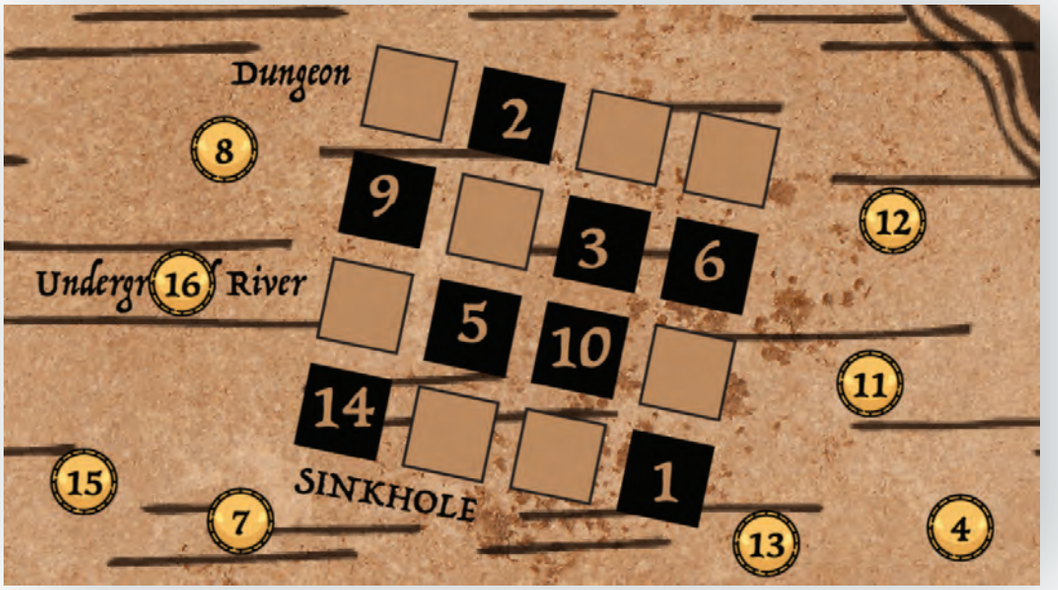

Solution:

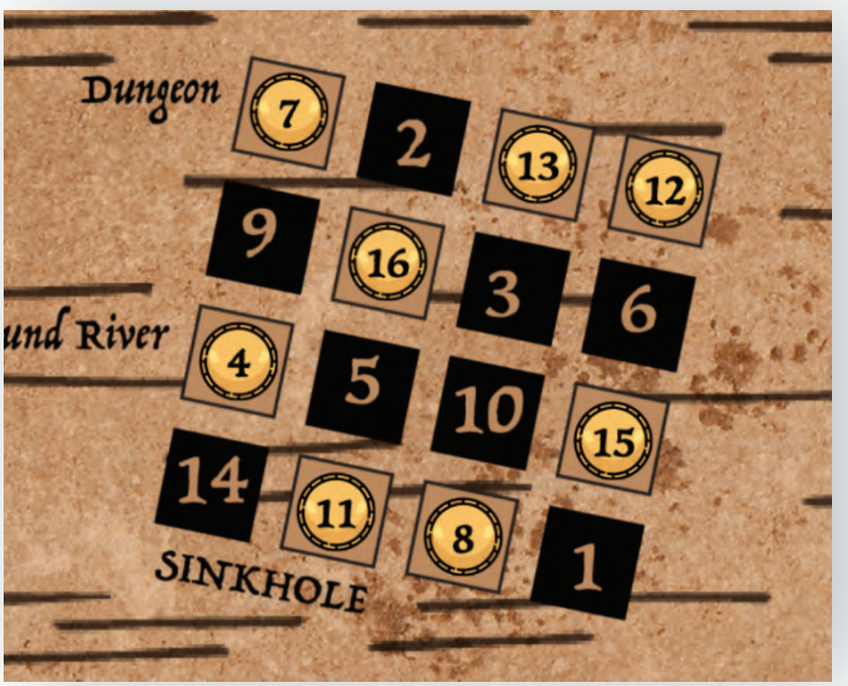

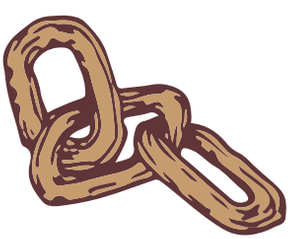

Slide 20

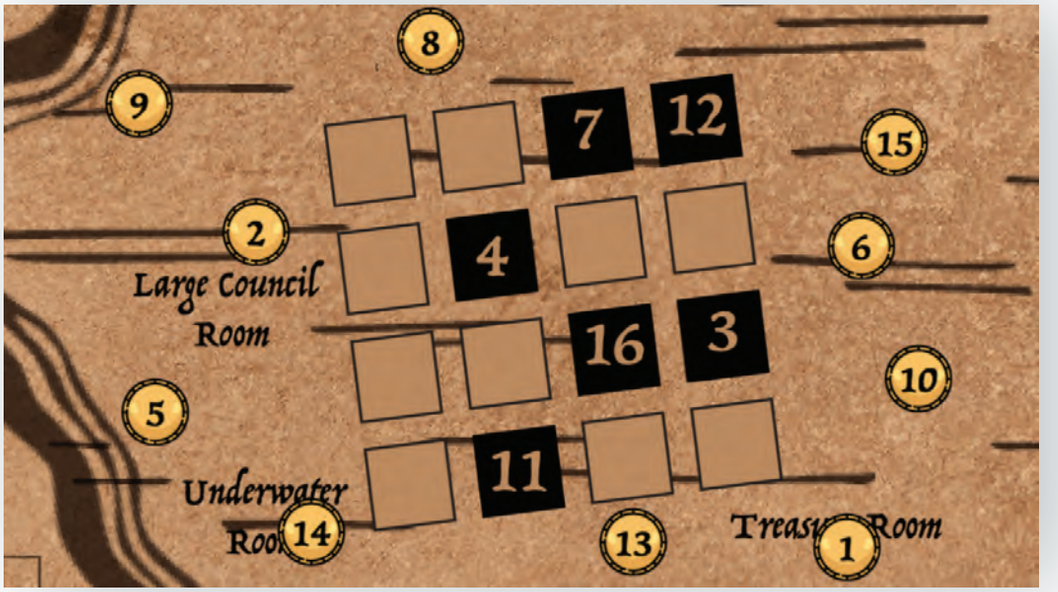

Solution:

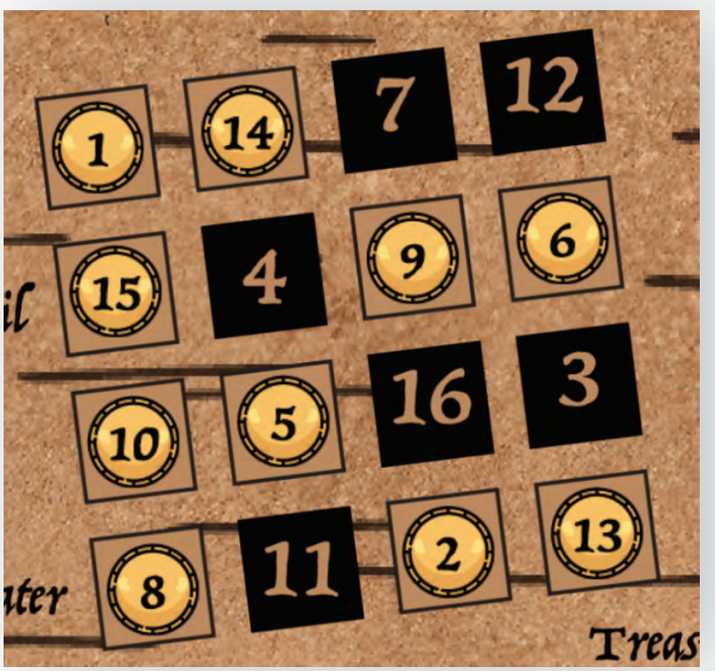

☠ **While traveling down the underground river, select the correct number from the ring surrounding each equation in order to keep from drowning in the trap.**

Slide 27

Position the numbers to make the equations true.

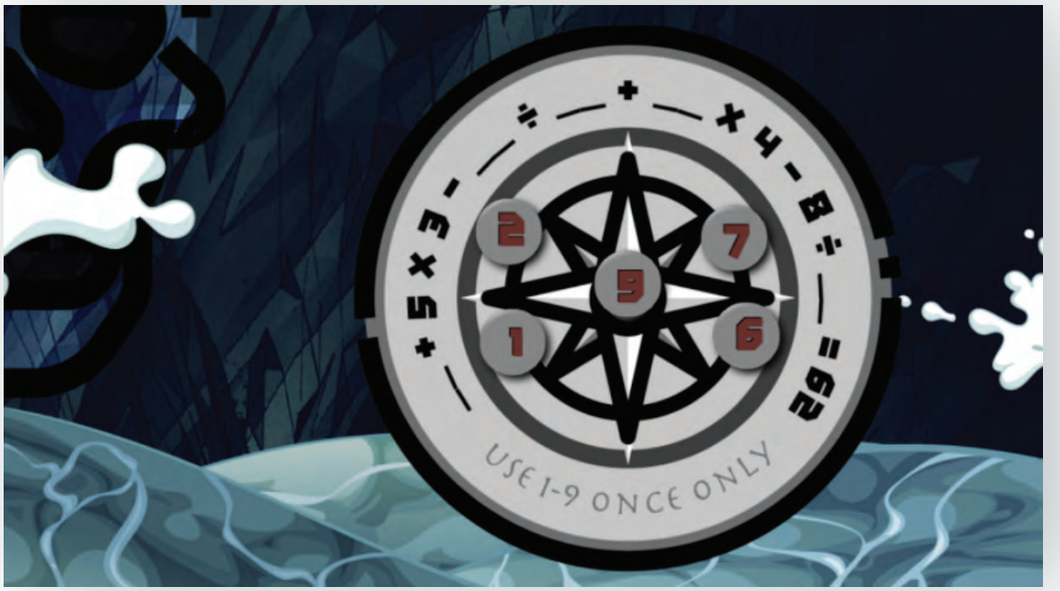

Solution:

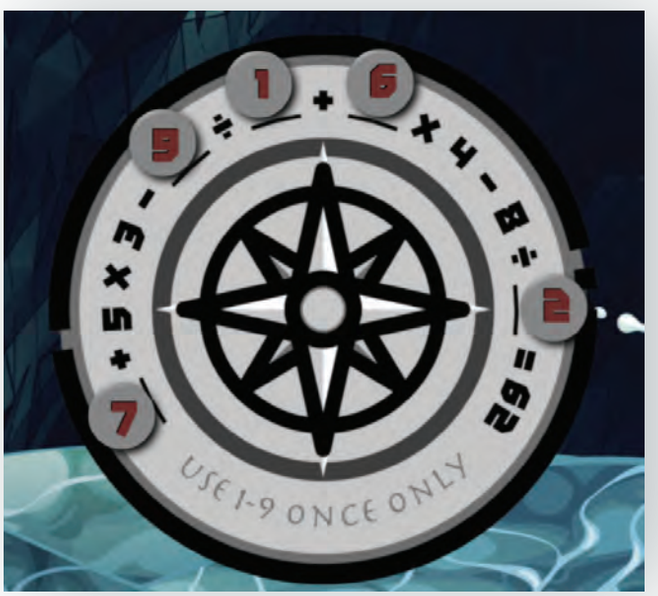

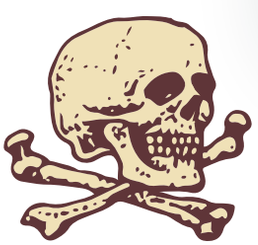

Slide 28

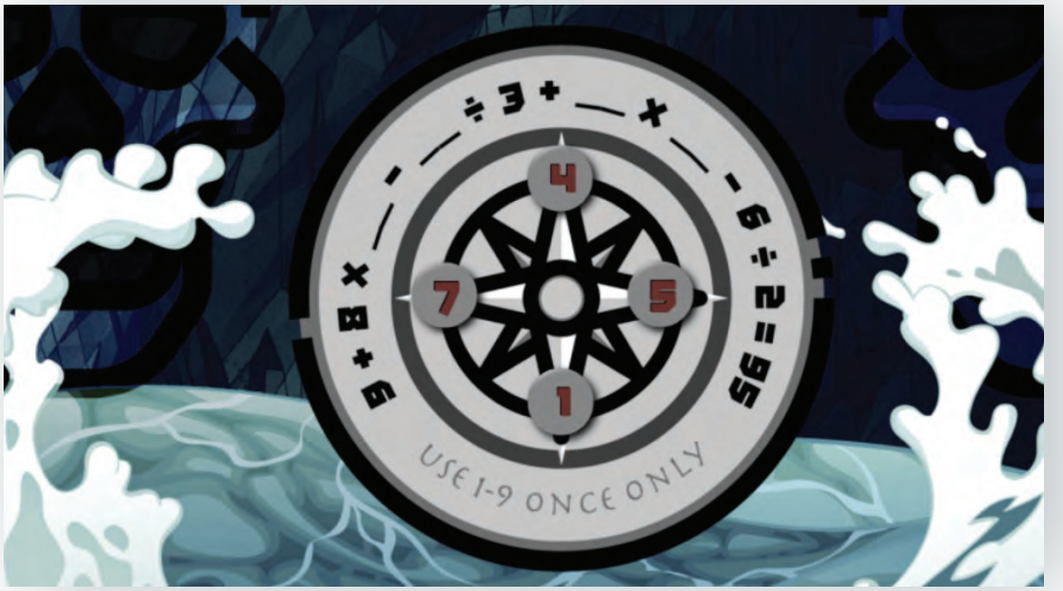

Solution:

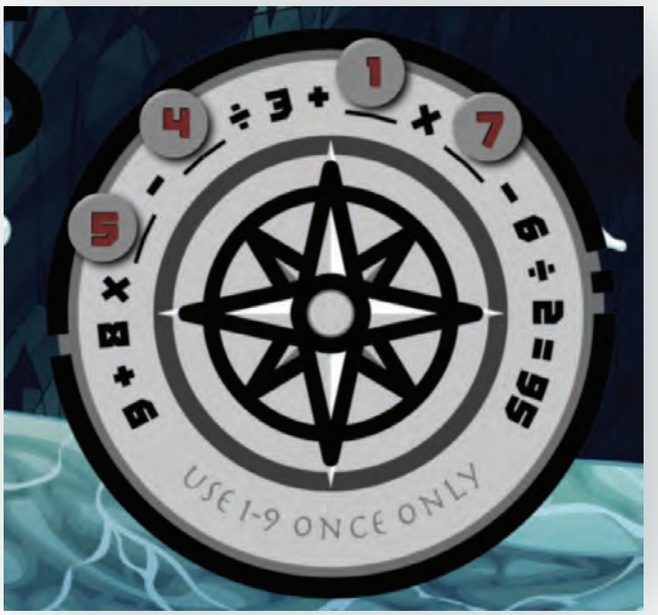

Slide 29

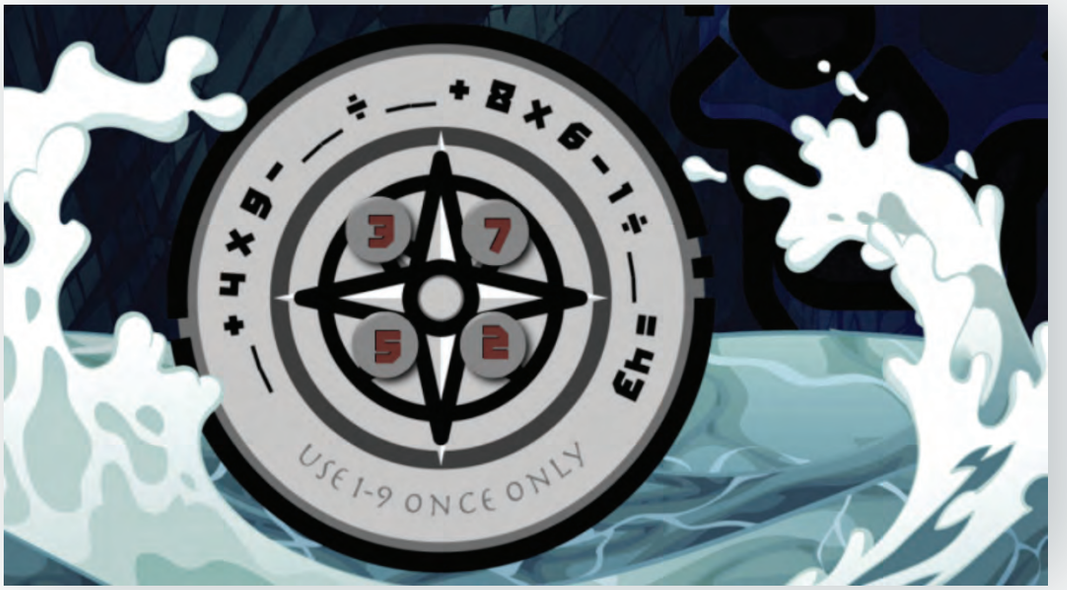

Solution:

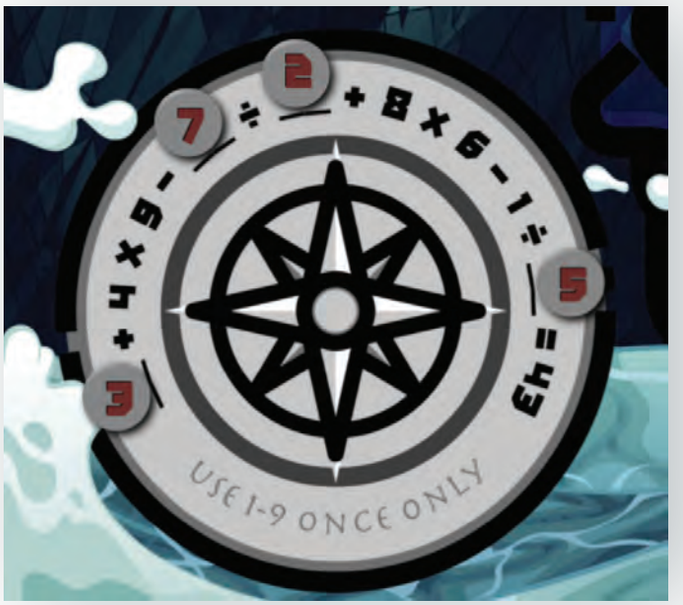

Day 2

Attempt to exit the sinkhole
through the underground cave system
(while getting a token for your captain), -
Discover evidence of a plot

☠ Map the path to cross the Crystal Cavern without danger.

Slide 34

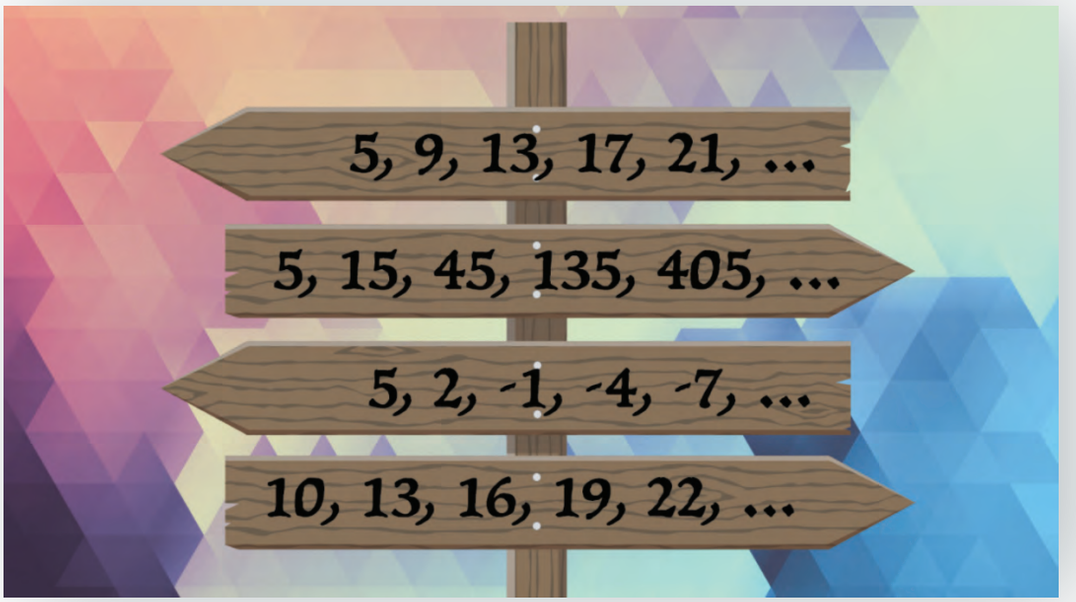

Students discuss which arrow section doesn't belong (there is a reason for every single one!) and then decide which way they want to go. There is help on "where to go" on the next slide.

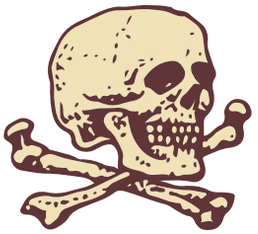

☠ Solve the code to enter the Treasure Room.

Slide 38

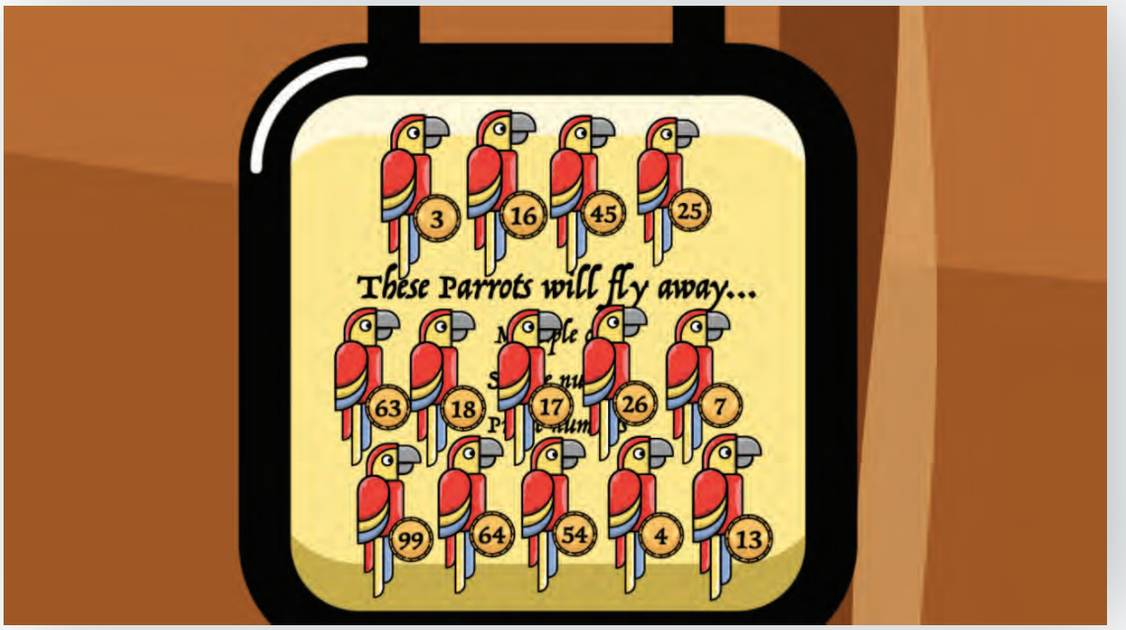

Determine which parrot is left after the following ones have flown away.

1) Parrots with a multiple of 9 fly away.
2) Square number parrots fly away.
3) Prime number parrots fly away.

Solution:
Last parrot is 26!
Prime: 3, 17, 7, 13
Square: 16, 25, 64, 4
Multiple of 9: 45, 63, 18, 99, 54

Slide 39

Answer the riddle.

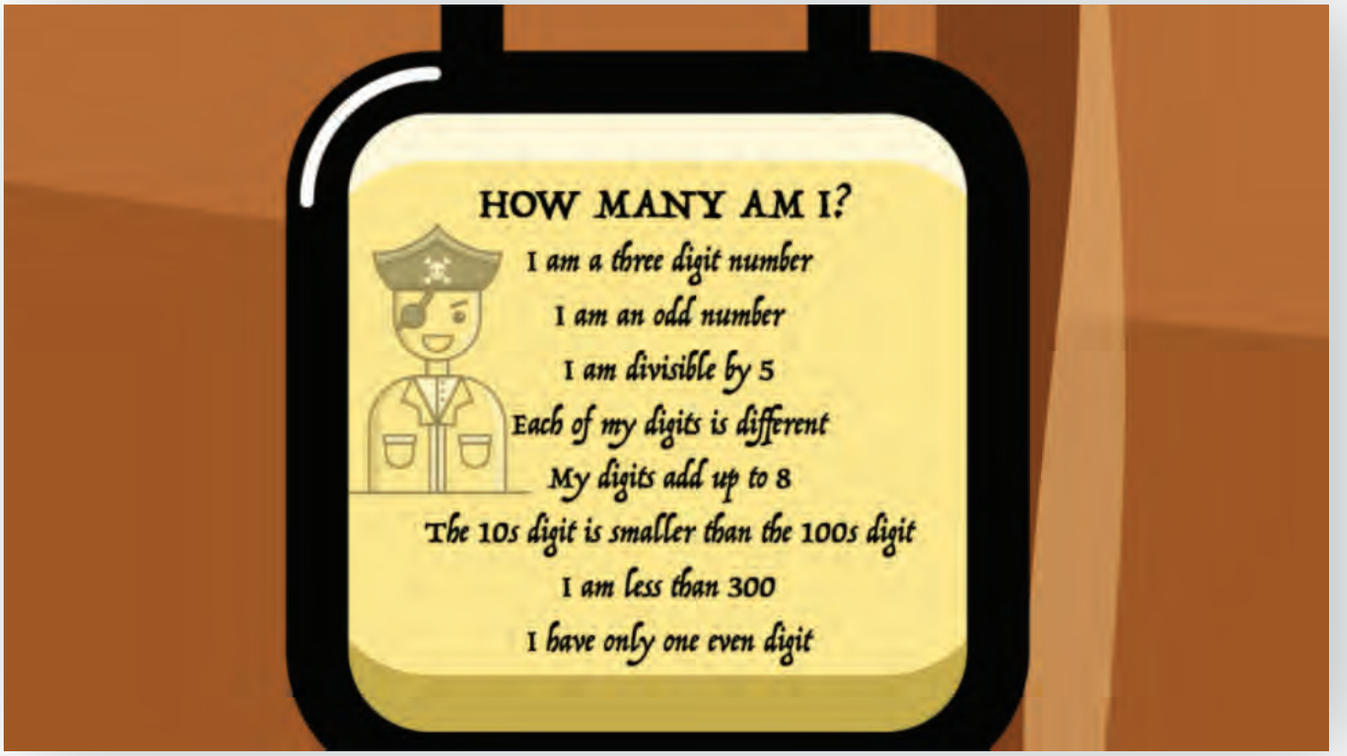

Solution: 215

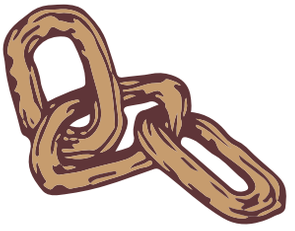

Slide 40

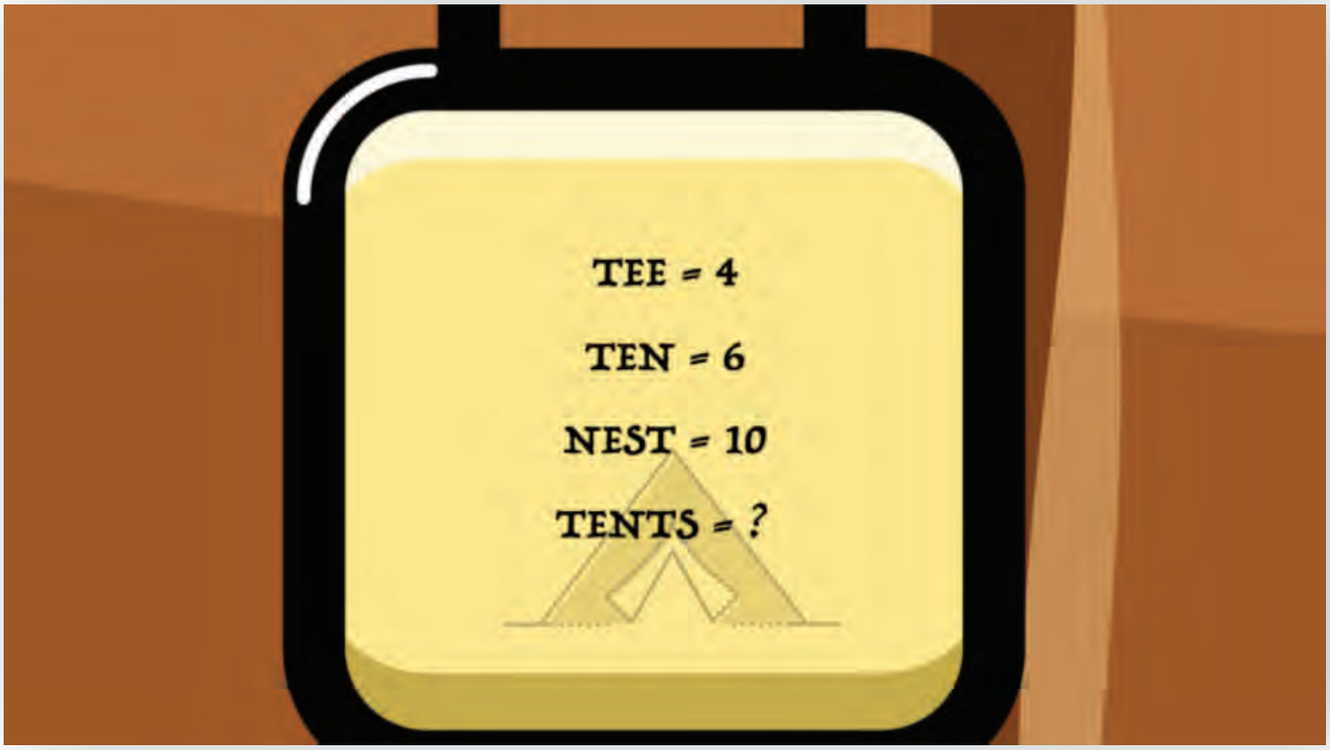

Answer the riddle.

Solution: E = 1
T = 2
N = 3
S = 4
TENTS = **12**

☠ Calculate to free the treasure you choose for your captain.

Slide 4.1

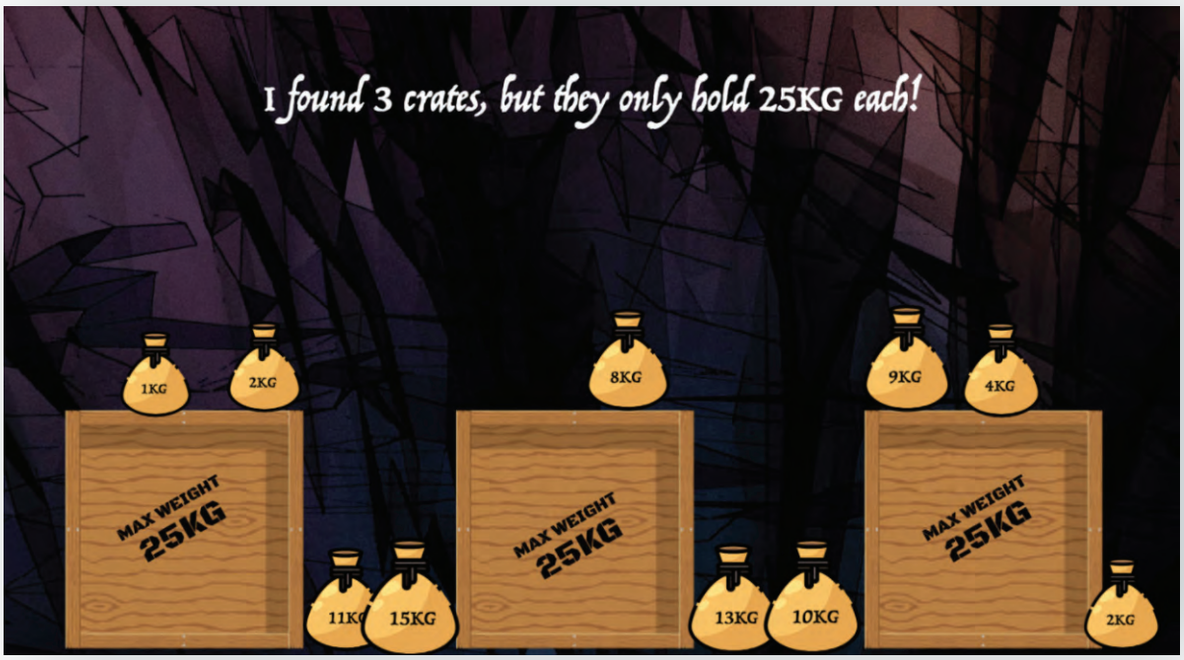

Add to 25 in each box.

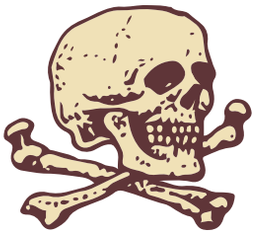

Solution:
MULTIPLE ANSWERS!

Examples:
{15,10} {13, 8, 4} {11,9,2,2,1}
{11,10,4} {15,8, 2} {13, 9, 2, 1}
{13,11,1} {15,8,2} {10,9,4,2}

Day 3

Spy on Swallowtail's pirates -
Uncover the plot against your captain

☠ **Solve the way to get into the Council Chamber through a back entrance (map the underwater route, as hinted at in the decoded map).**

Slide 50

Complete the magic square by moving the pieces around so that each row, column and diagonal have the same sum -- 34.

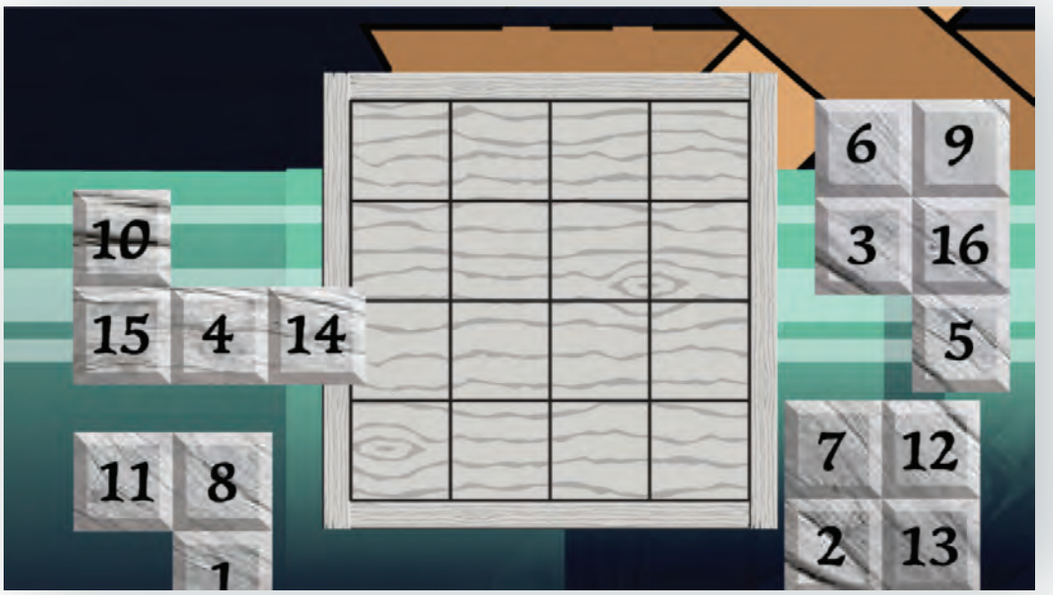

Solution:

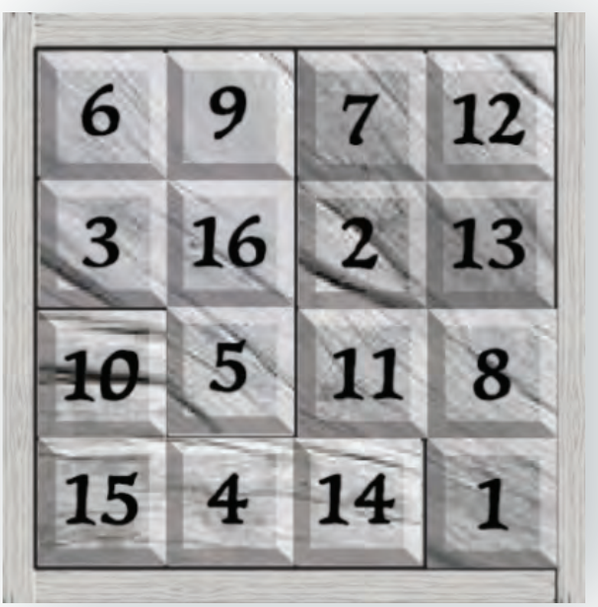

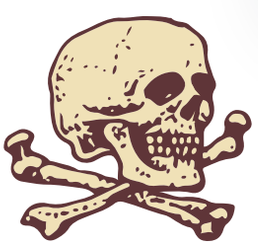

Slide 51

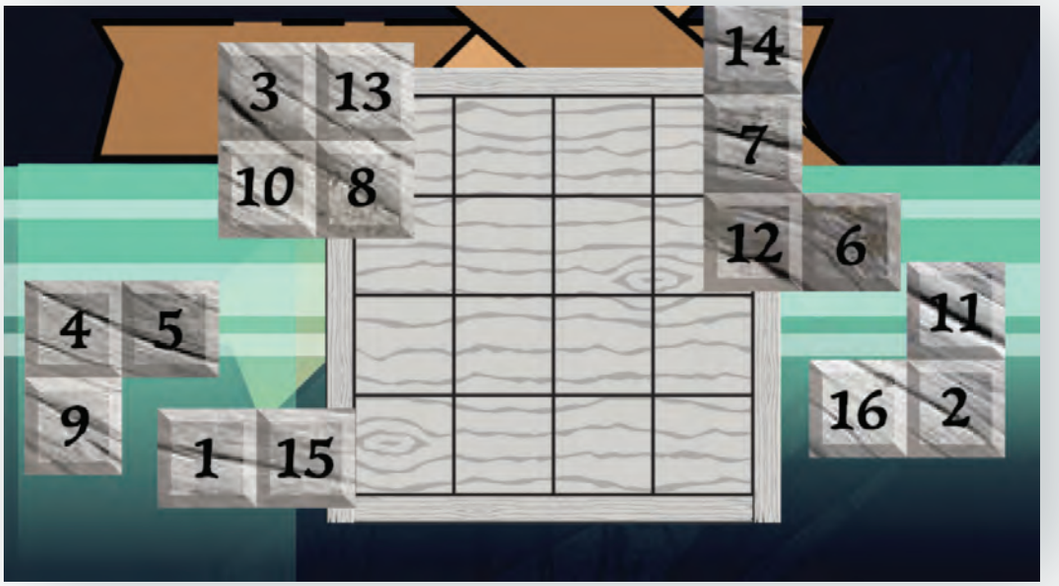

Solution:

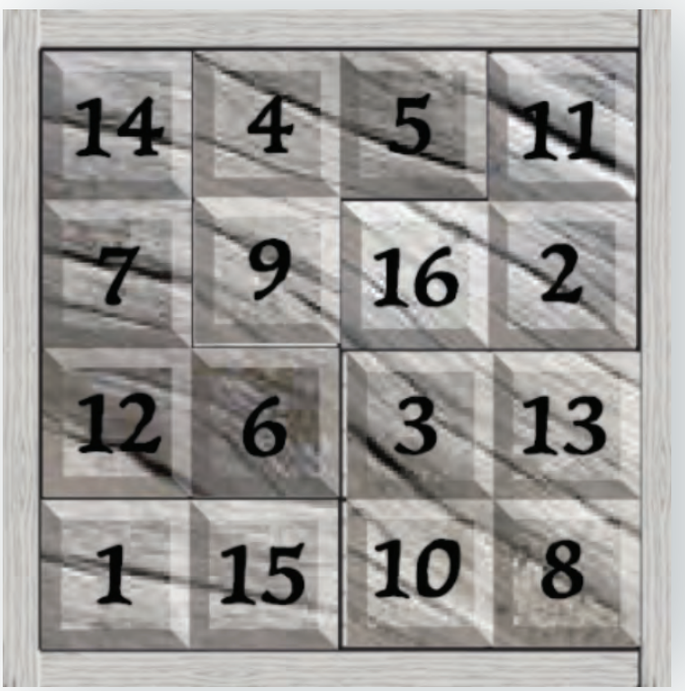

Slide 52

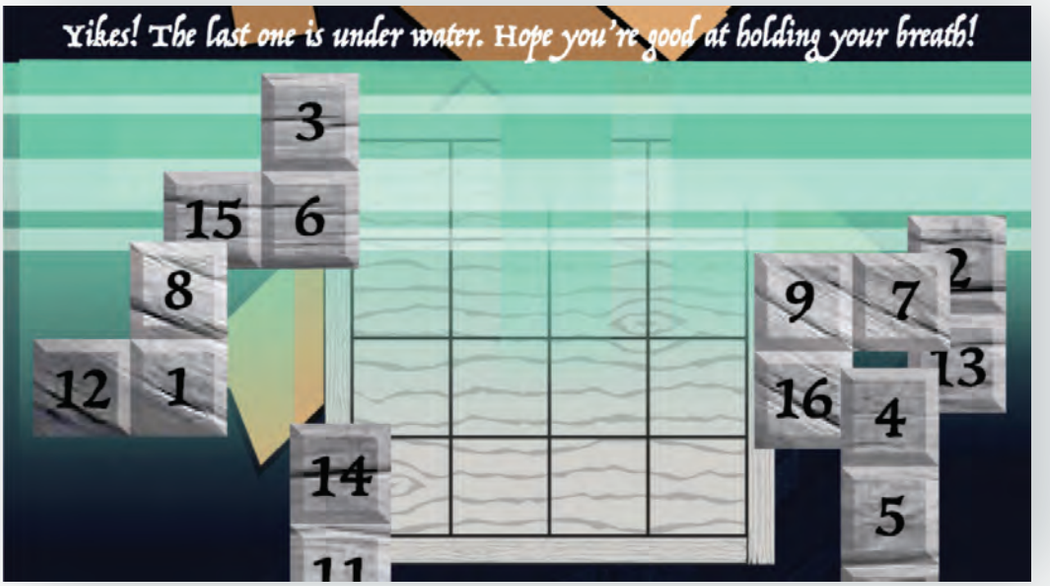

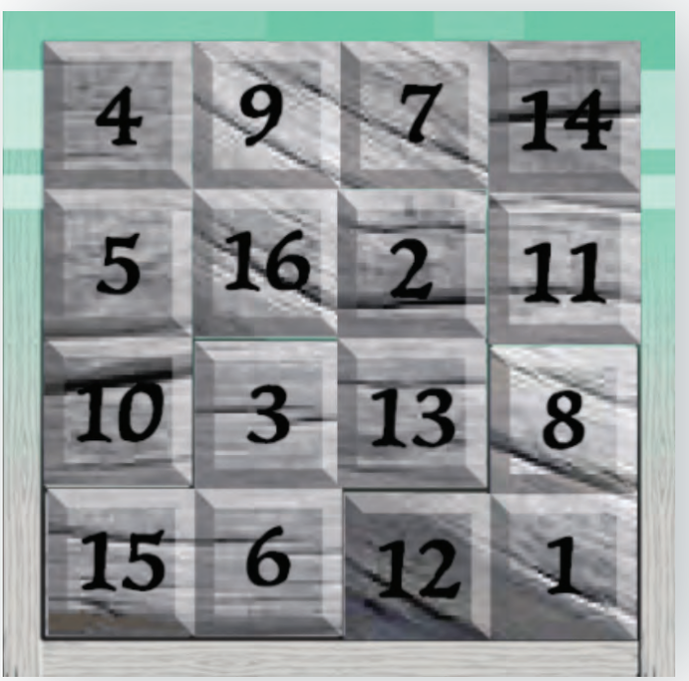

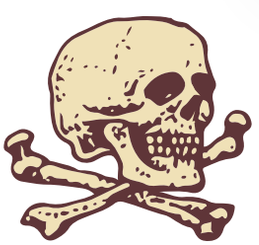

Solution: Note that this one is a little ticky with multiple pieces that are the same shape, so it's important to make sure they fit and produce the right solution.

☠ Disengage the booby trap at the back of the Chamber.

Slide 55

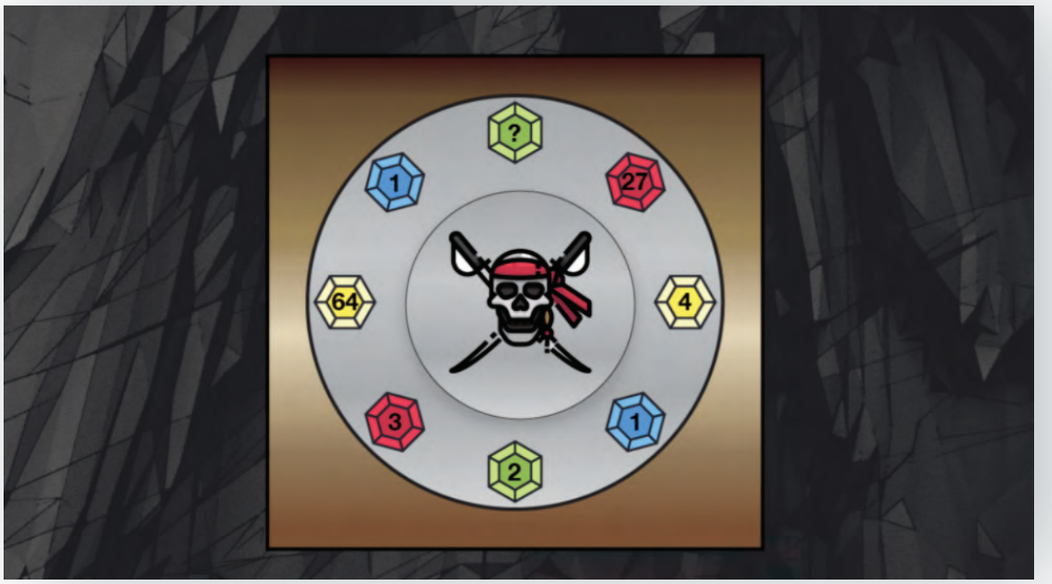

Solution: Cube the lower number to get the higher number (same color jewels). 2^(3) = 8

Slide 56

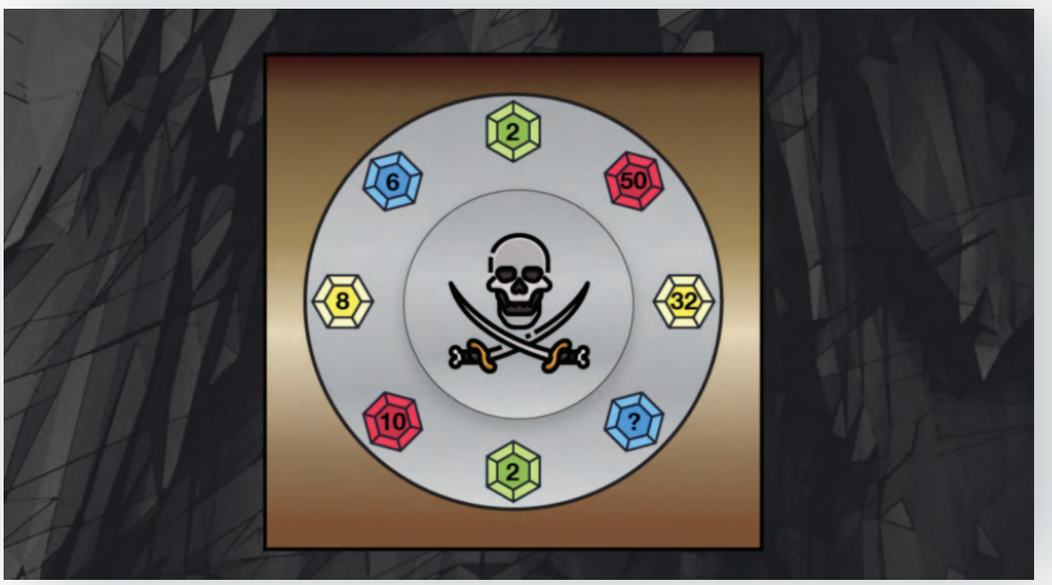

Solution: Square smaller number and divide by 2 to get larger number 6^(2) = 36/2 = 18

Slide 57

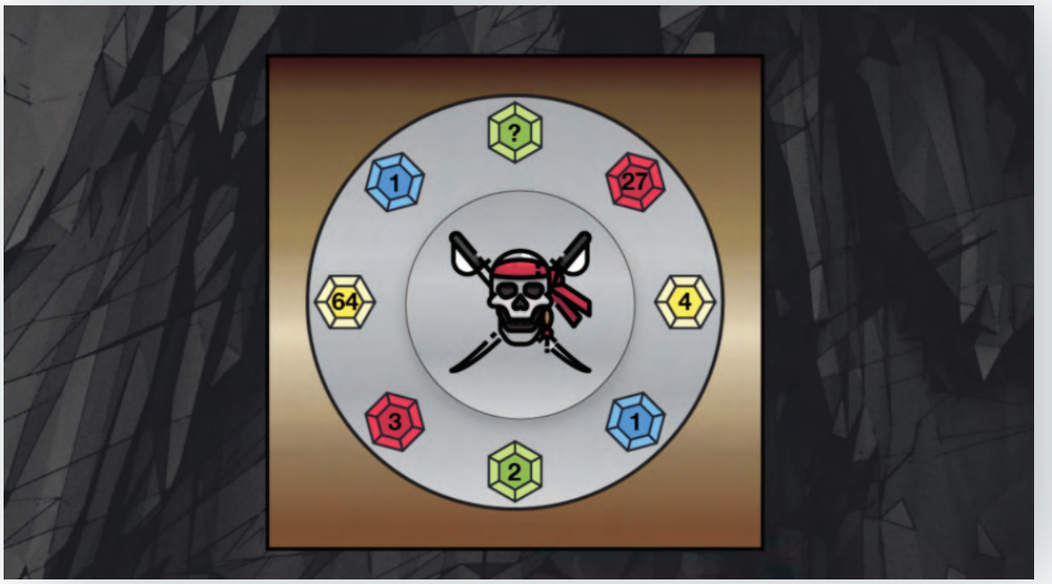

Solution: Divide larger number by 5, then subtract 3
310/5 = 62 - 3 = **59**

Slide 59

Solve the riddle.

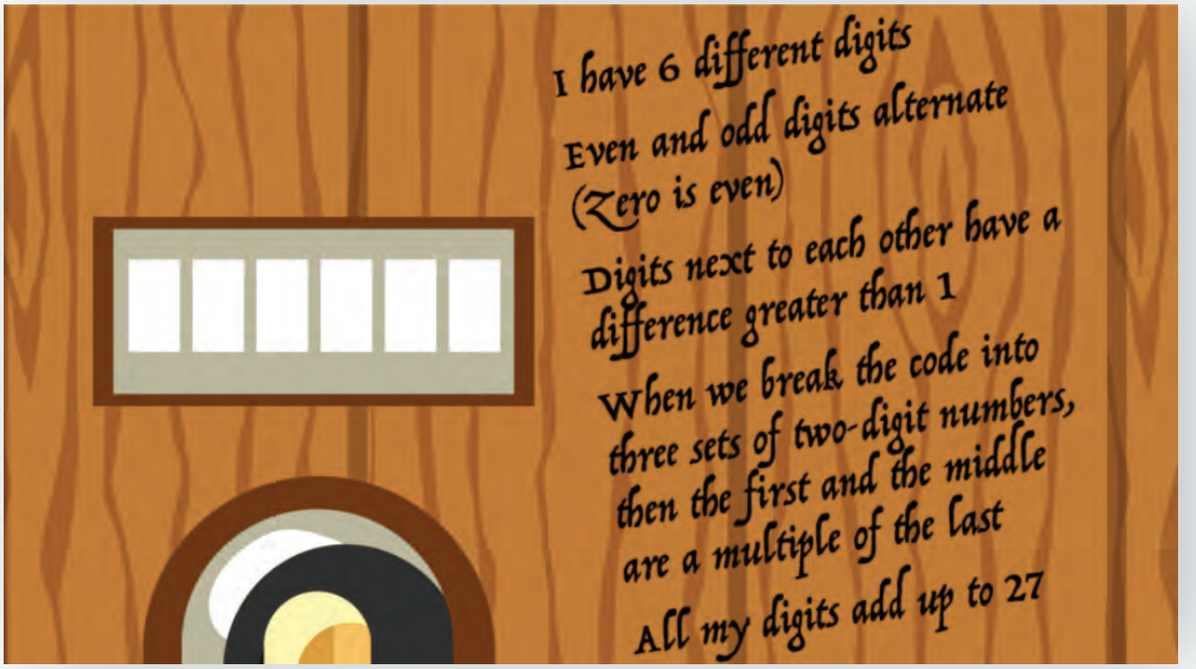

Solution: Multiple answers - one possible answer: 692703

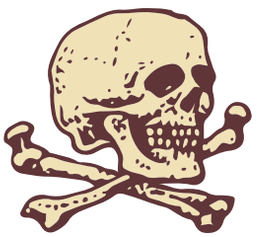

Slide 60

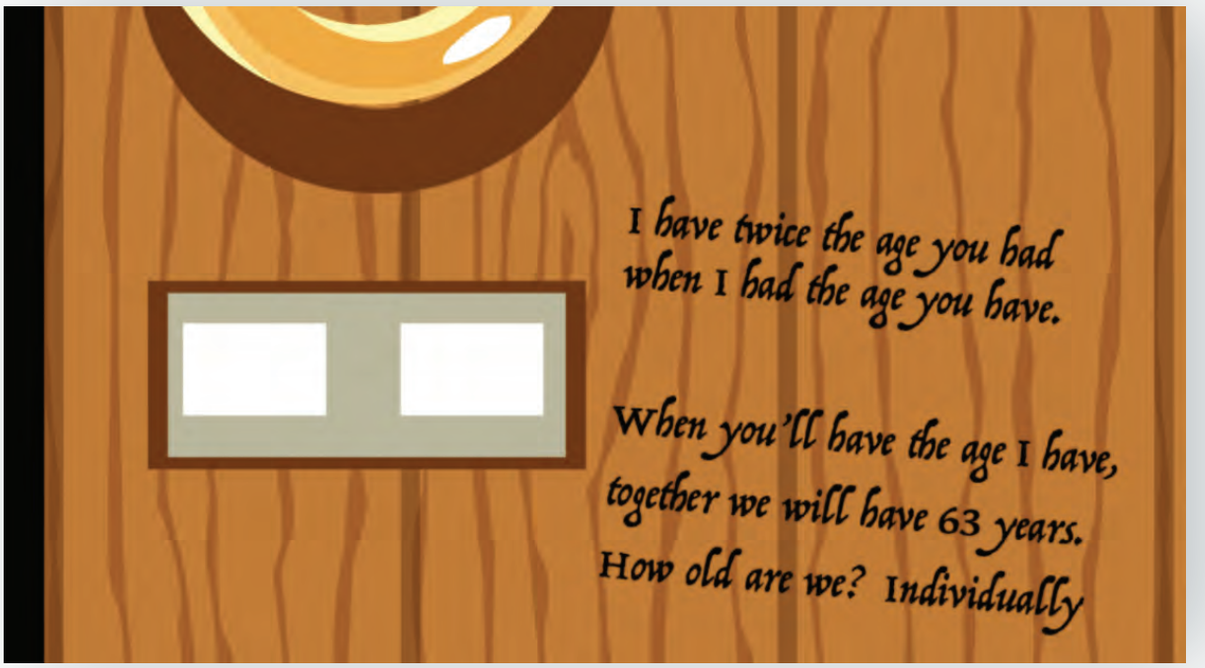

Solve the riddle

Solution: 28 and 21

Day 4

Foil the plot -

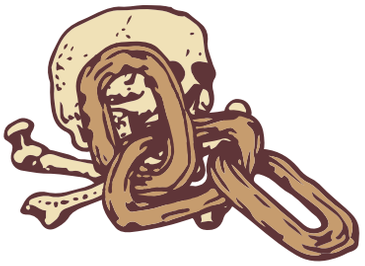

Escape the sinkhole

Solve the puzzle to open the doorway to the Hidden Harbor.

Slide 72

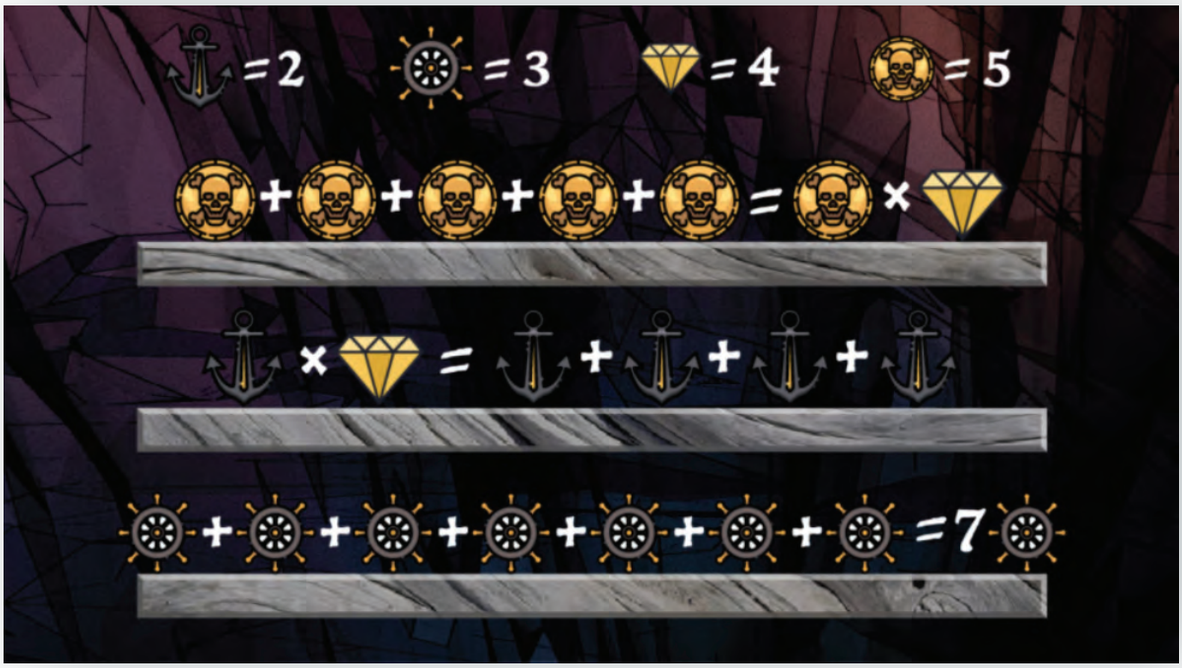

Determine the shelf that is false.

Solution: The first shelf is false.

Slide 73

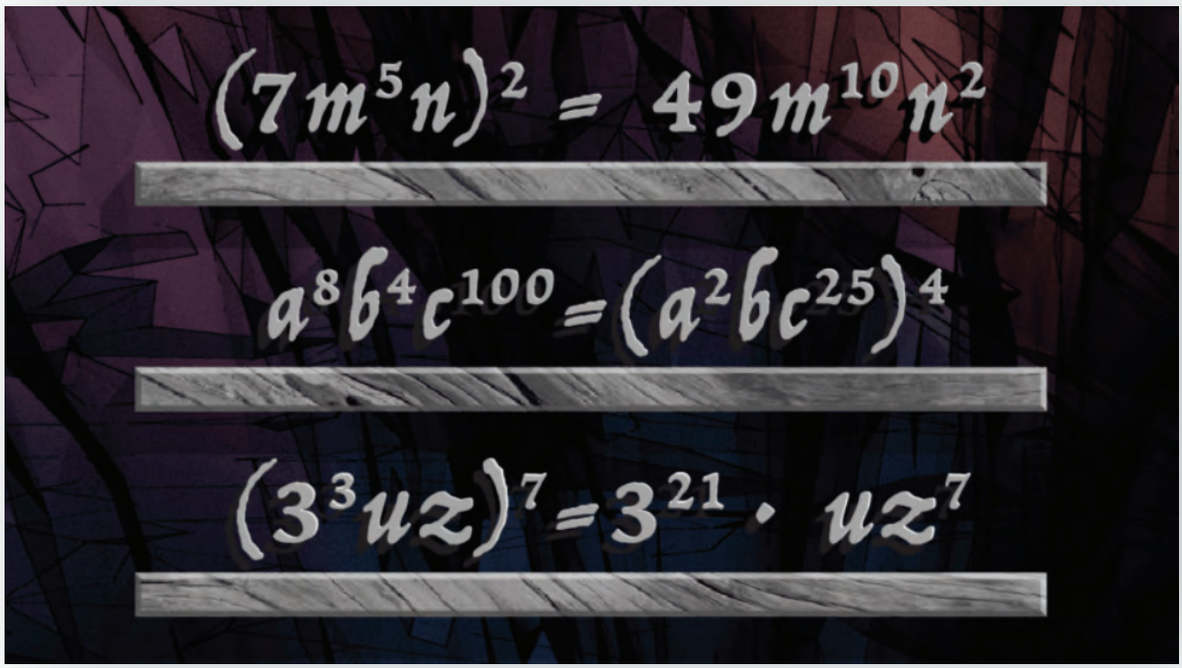

Solution: The third shelf is false.

Slide 74

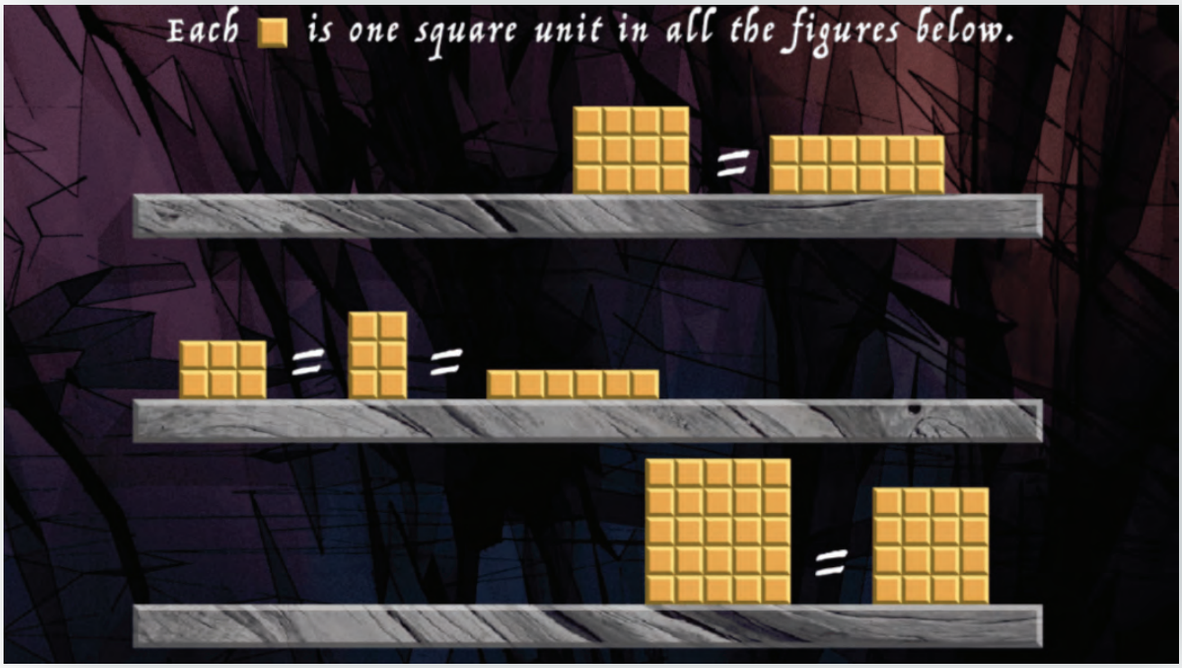

Solution: The third shelf is false.

Slide 75

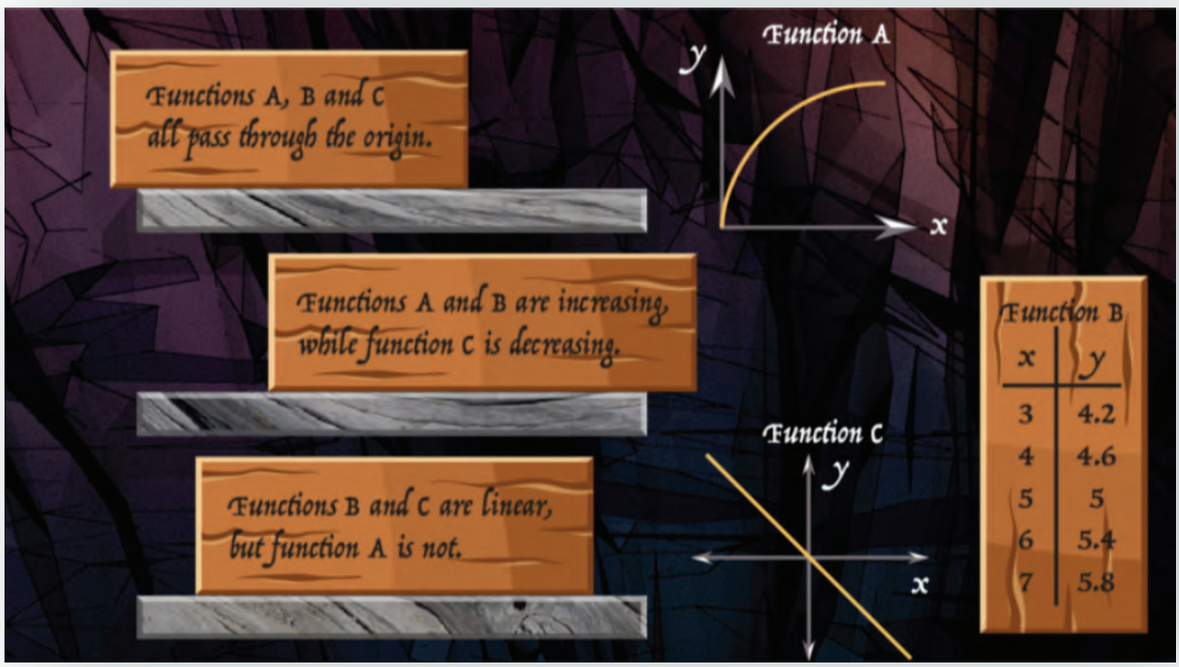

Lorem ipsum

Solution: The first shelf is false.

☠ At the Hidden Harbor, use a series of pulleys as an elevator system to reach the cage of the trained swallows, then solve the lock to open their cage and send a message of warning to your Captain.

Slide 78

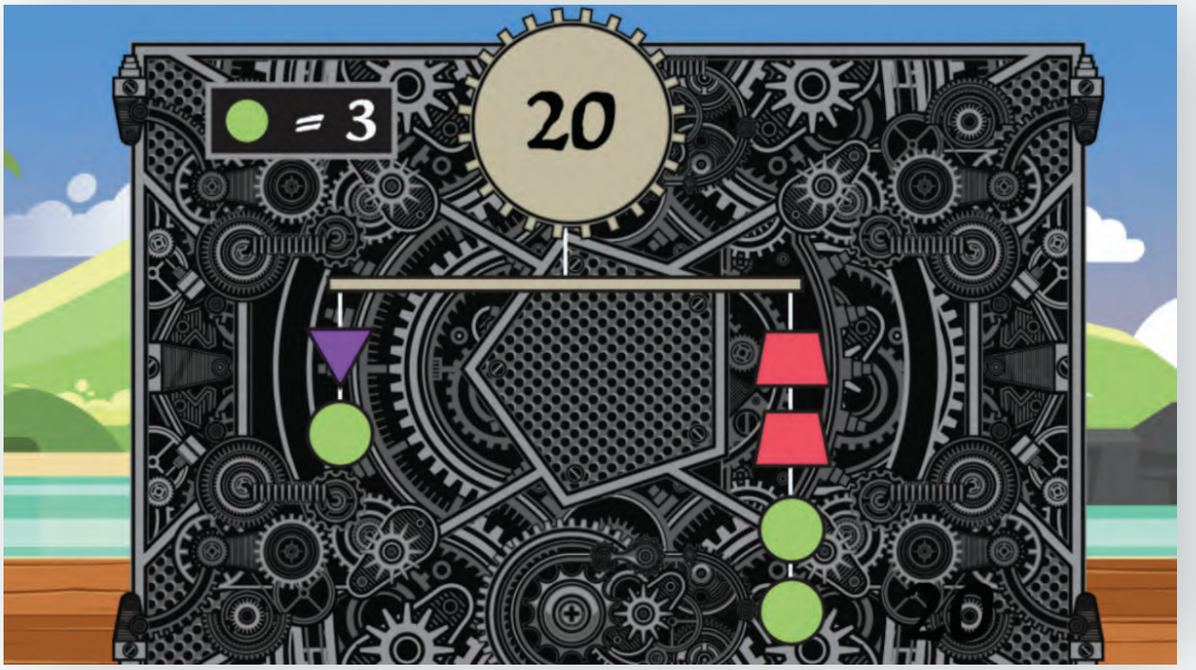

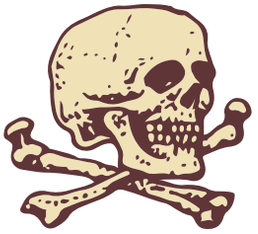

Solution:
Green Circle = 3
Purple Triangle = 7
Red Trapezoid = 2

Slide 79

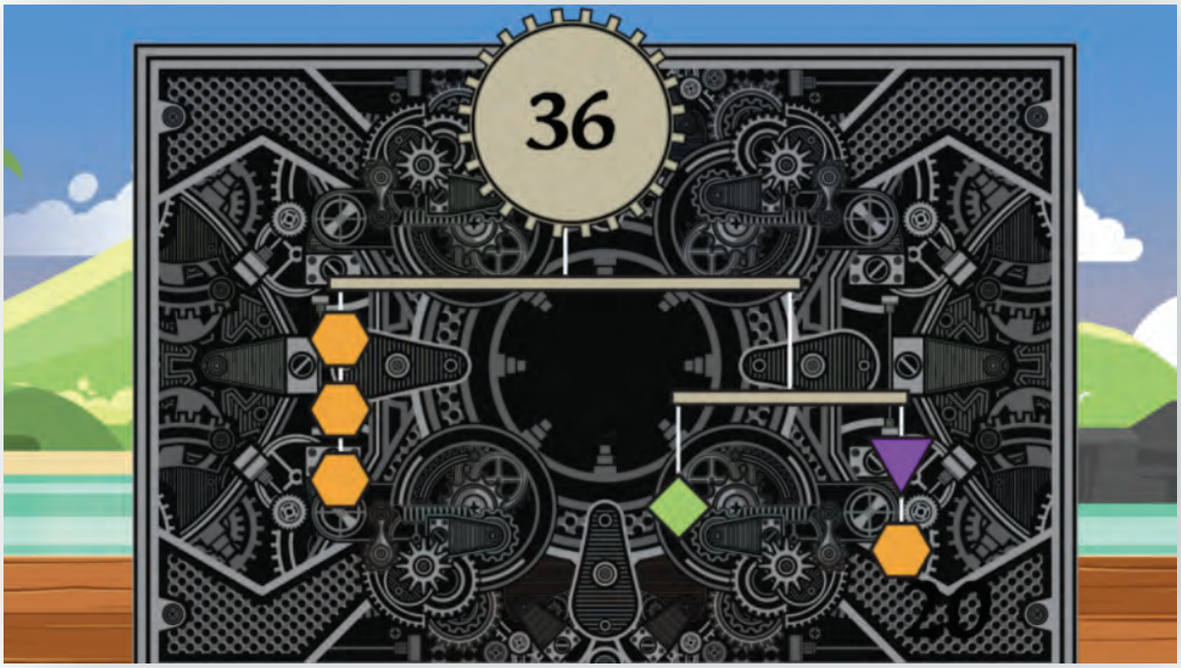

Solution:
Orange Hexagon = 6
Green Diamond = 9
Purple Triangle = 3

Slide 80

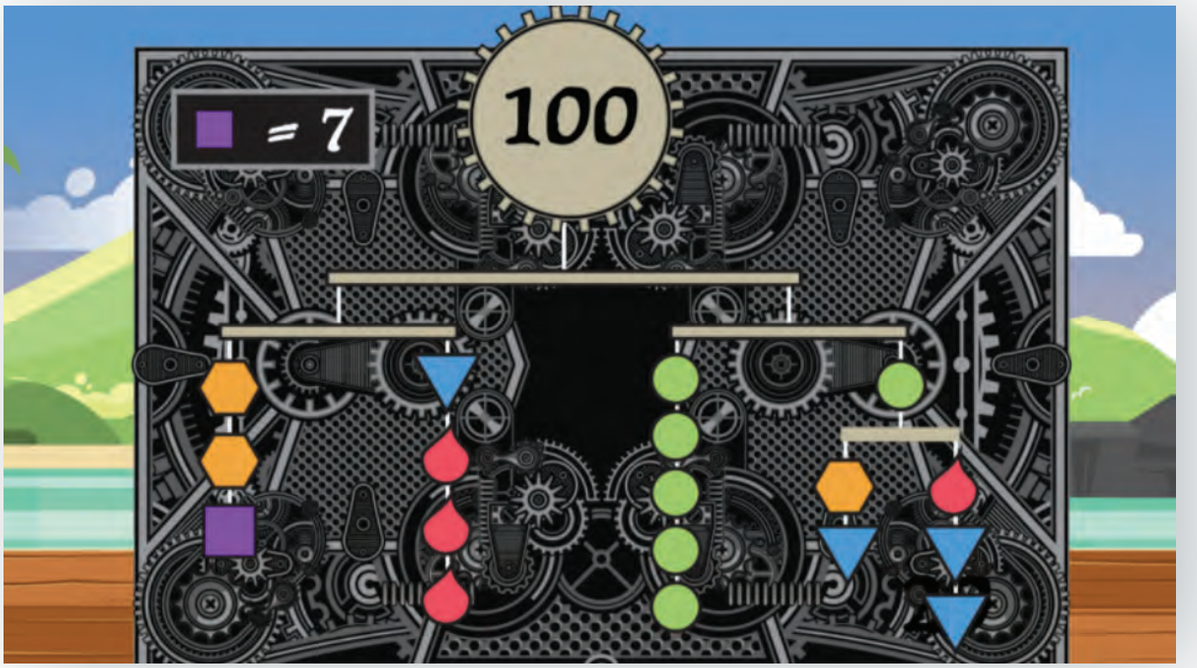

Solution:
Orange Hexagon = 9
Blue Triangle = 1
Red Teardrop = 8
Green Circle = 5

Slide 81

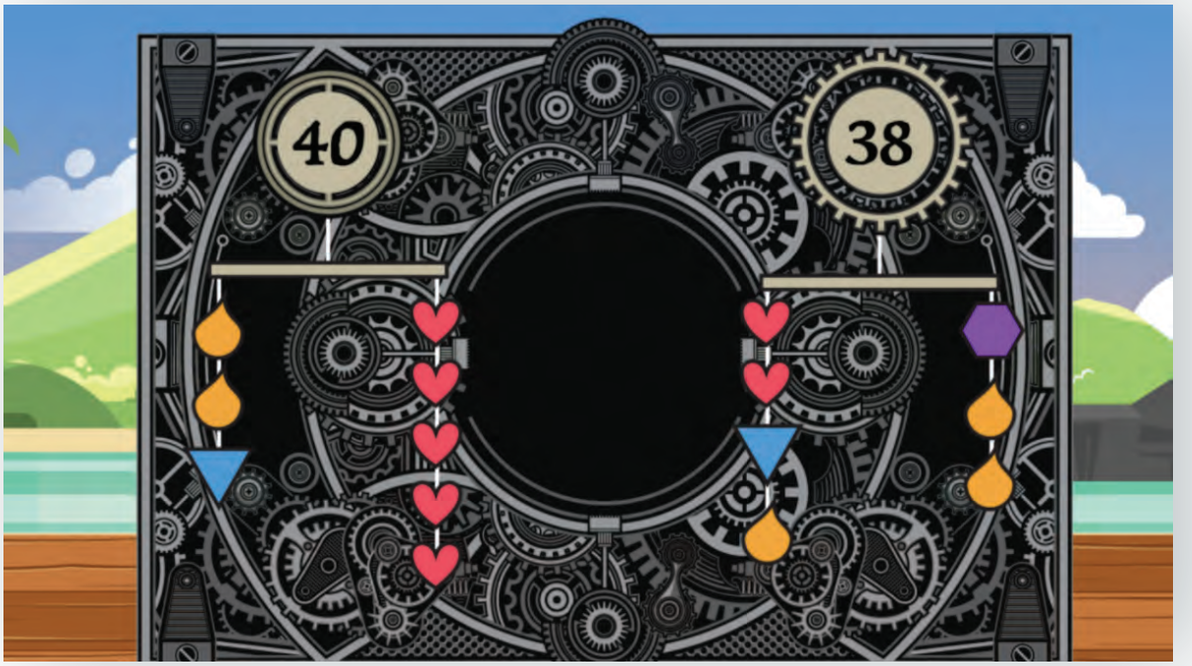

Solution:
Orange Teardrop = 9
Blue Triangle = 2
Red Heart = 4
Purple Hexagon = 1

Hint: Using a system here is helpful. You can find hearts first and then set up a system to find the triangle and teardrop.

Slides 82/83

Students will need to move the scrolls around to find the other hidden ones. Then they will figure out the code and use it to translate the message.

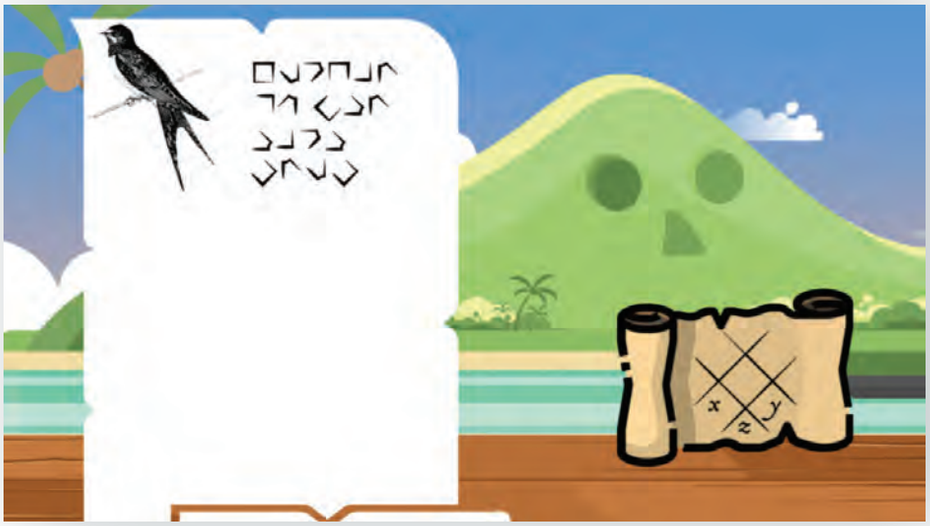

Solution:

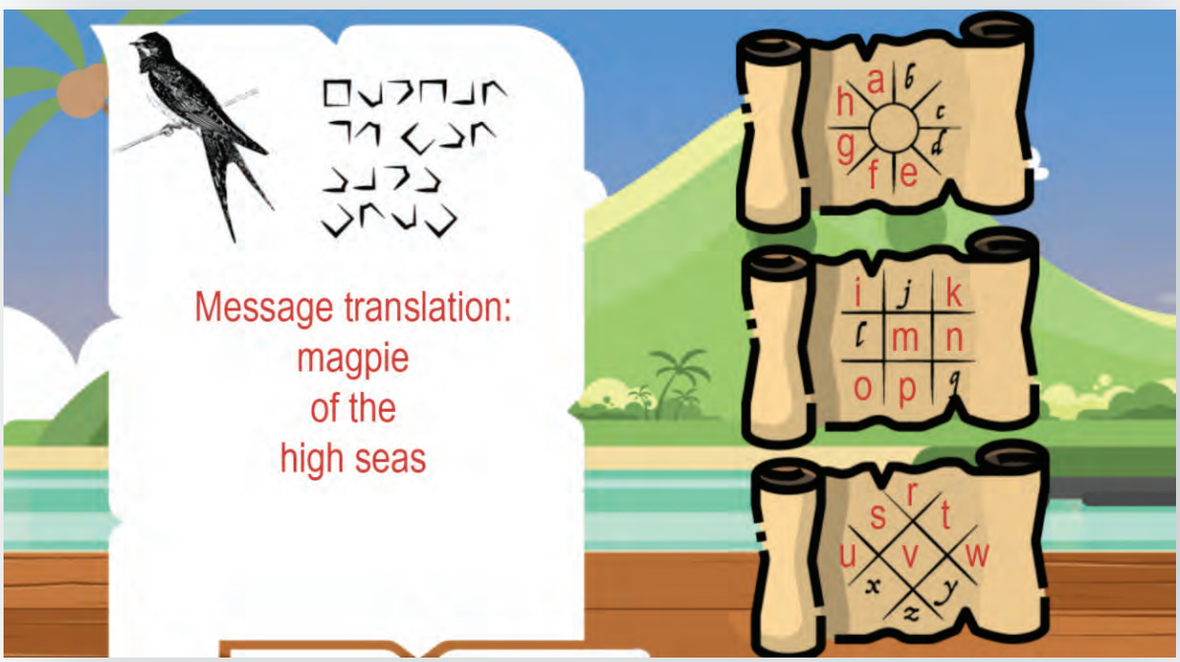

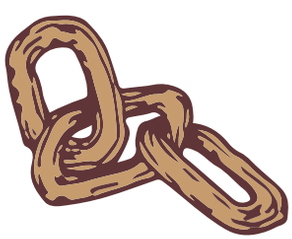

☠ **Steal a boat and exit the Harbor without setting off the explosives at its mouth.**

Slide 87

Using the numbers 1-8, arrange to have each horizontal and vertical line add to the middle number.

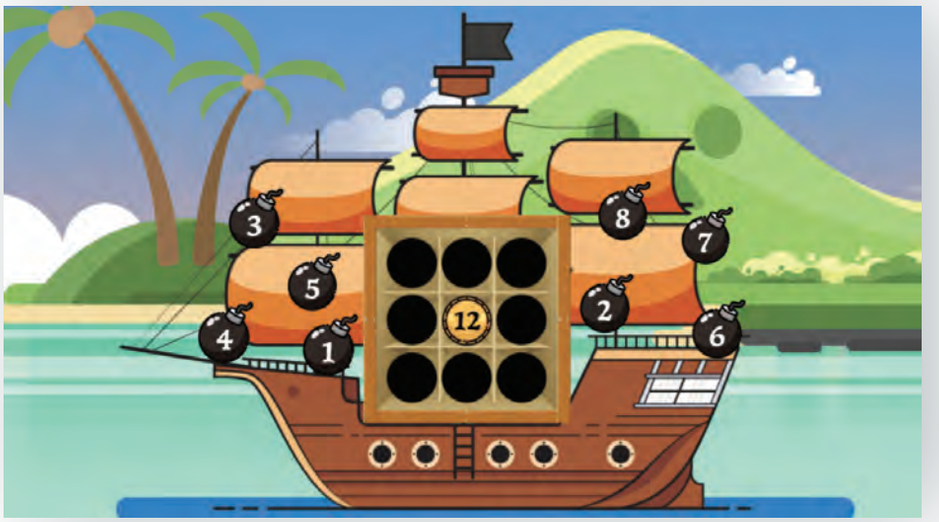

Solution:

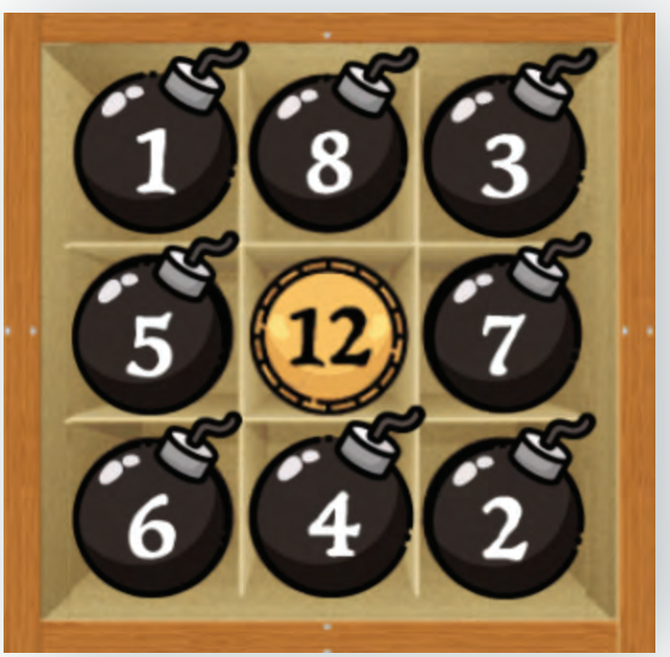

Slide 88

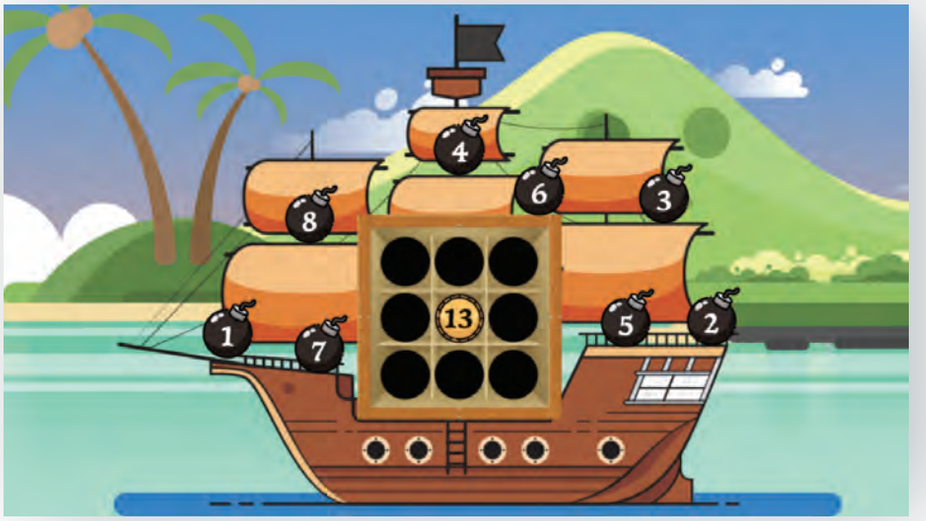

Solution:

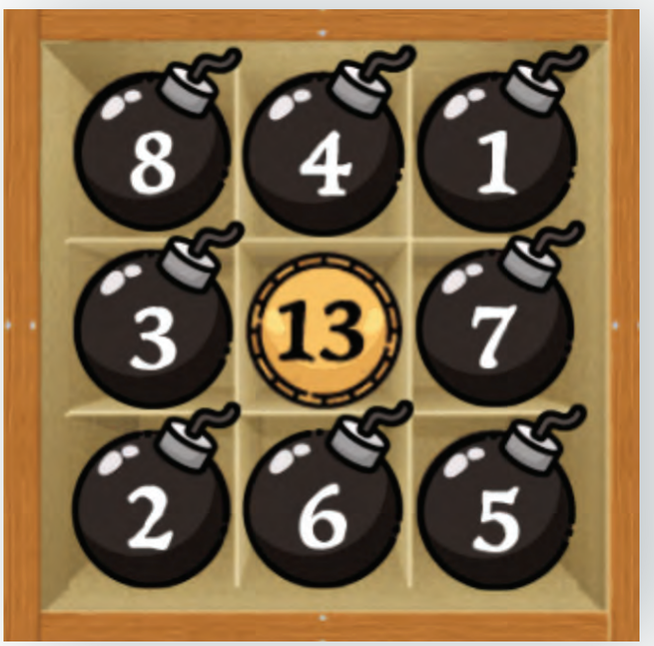

Slide 89

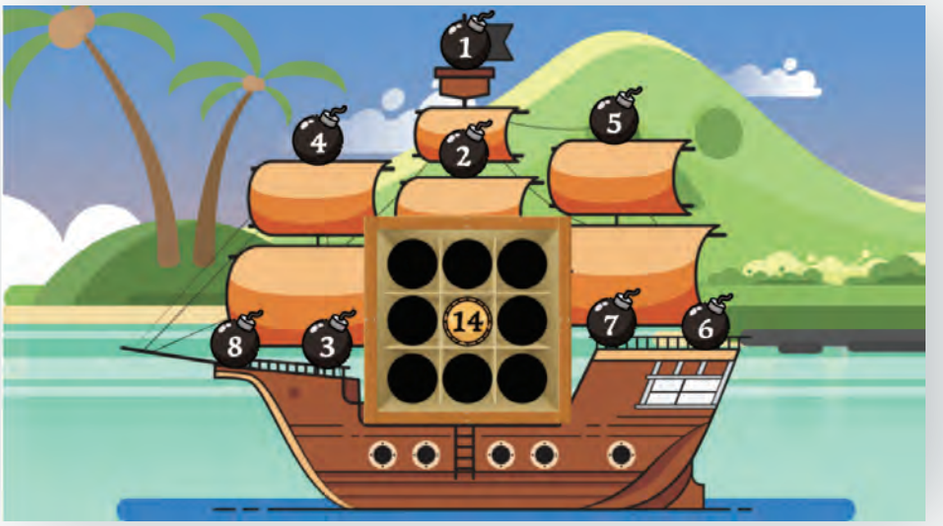

Solution:

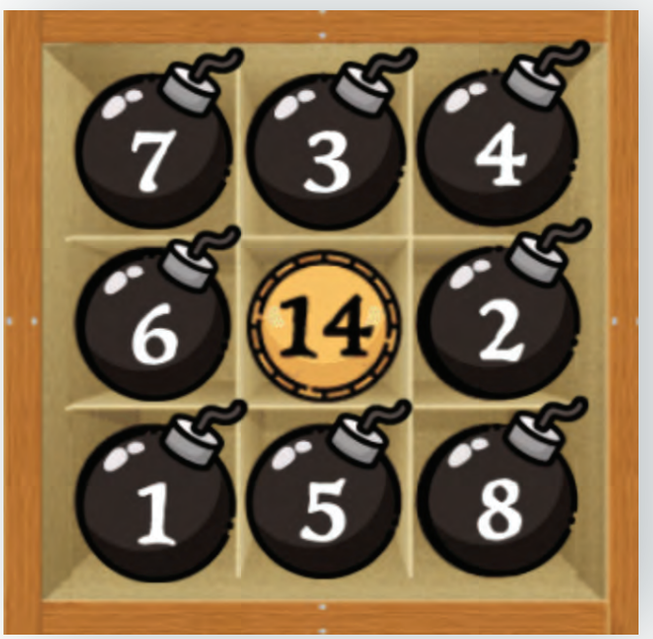

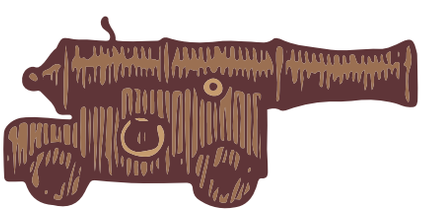

Slide 90

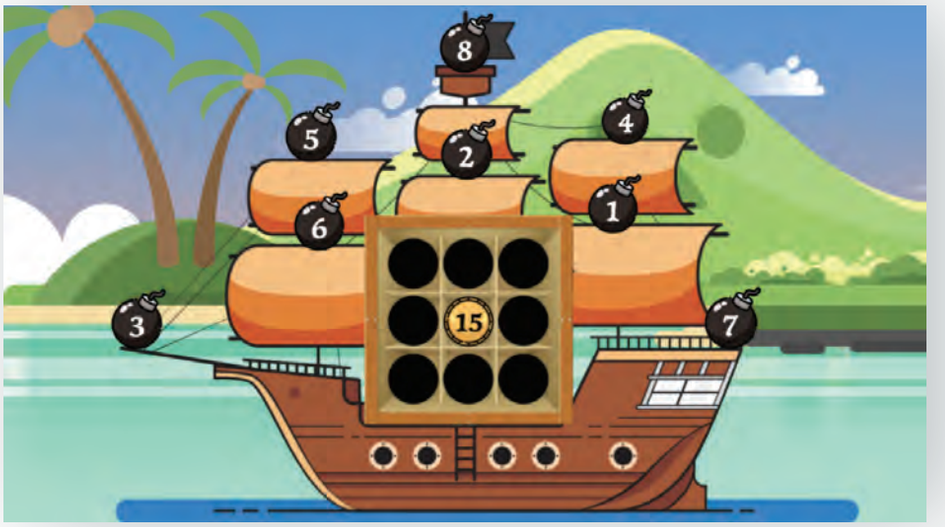

Solution:

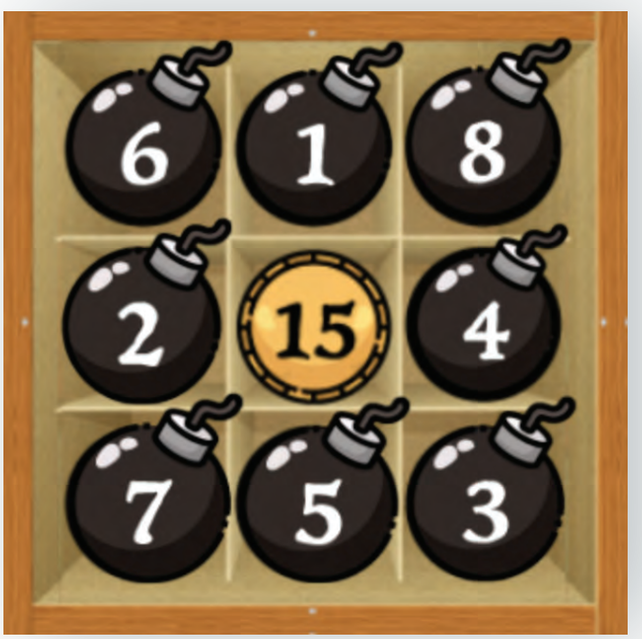